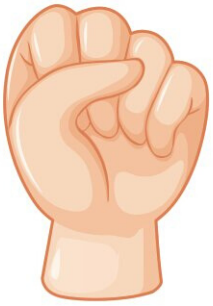

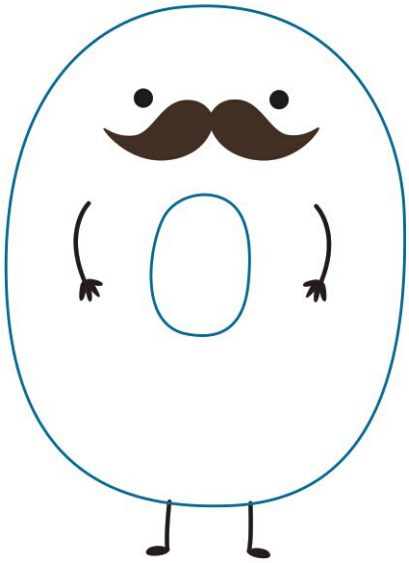

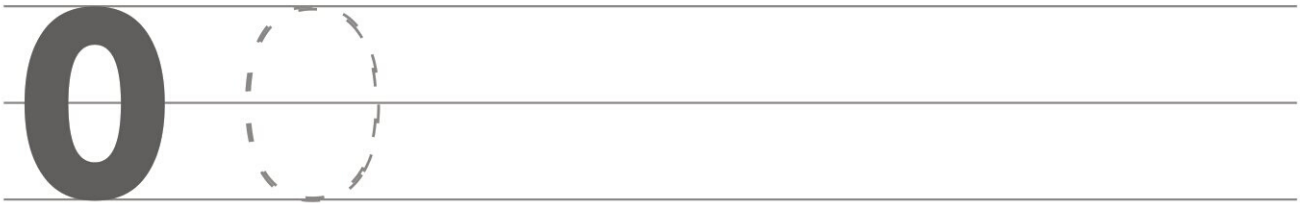

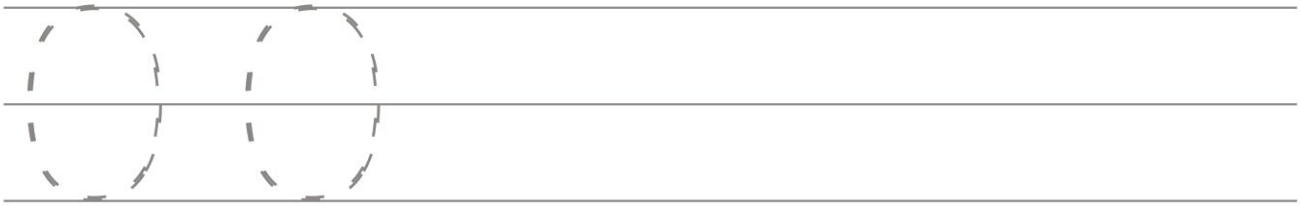

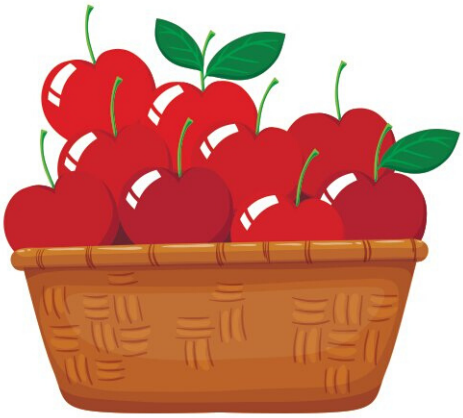

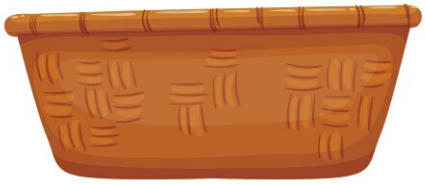

В тази кошница има 9 ябълки. А колко са в тази кошница?

В кошницата имаше 5 ябълки, 2 от тях са изяли. Колко ябълки са в кошницата сега?

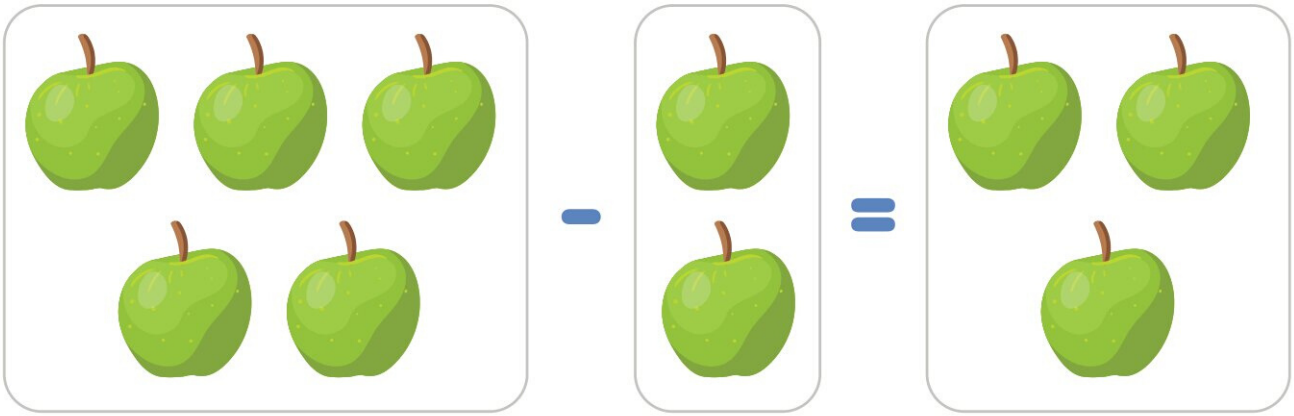

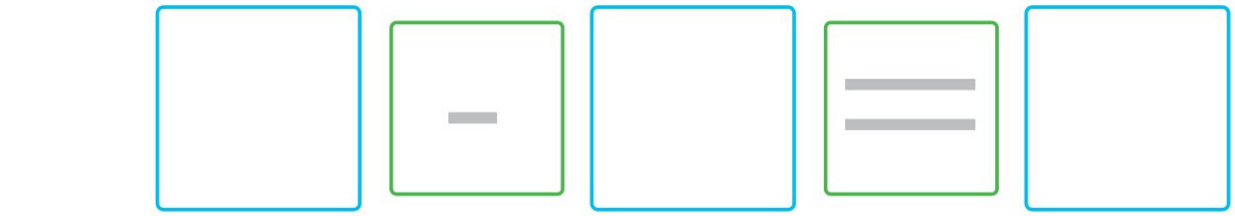

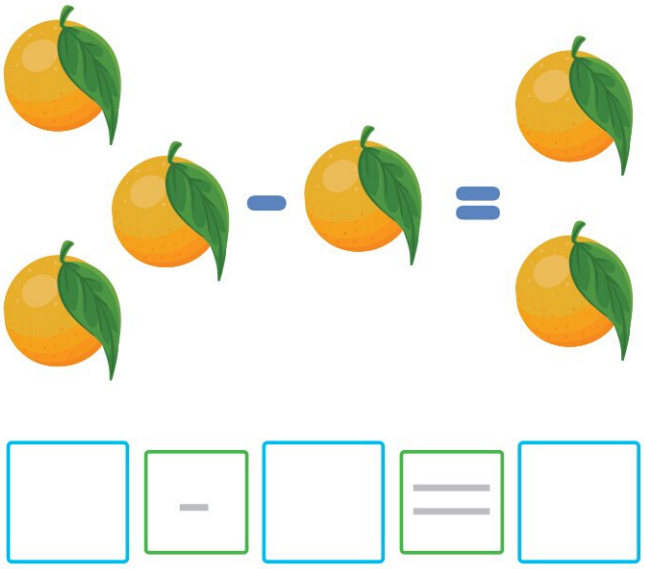

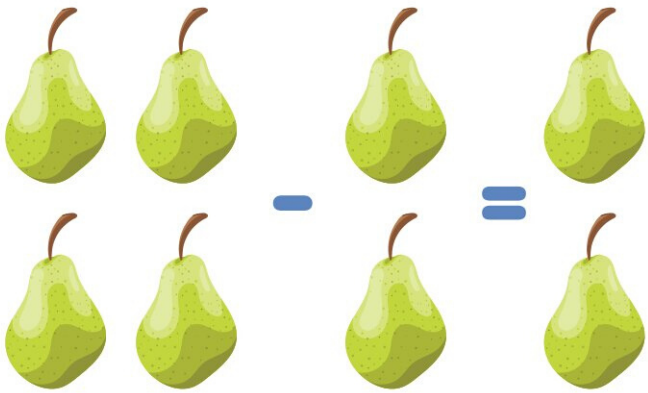

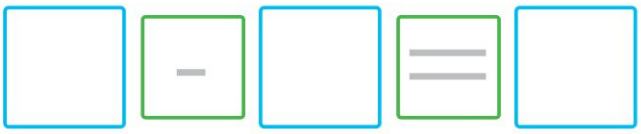

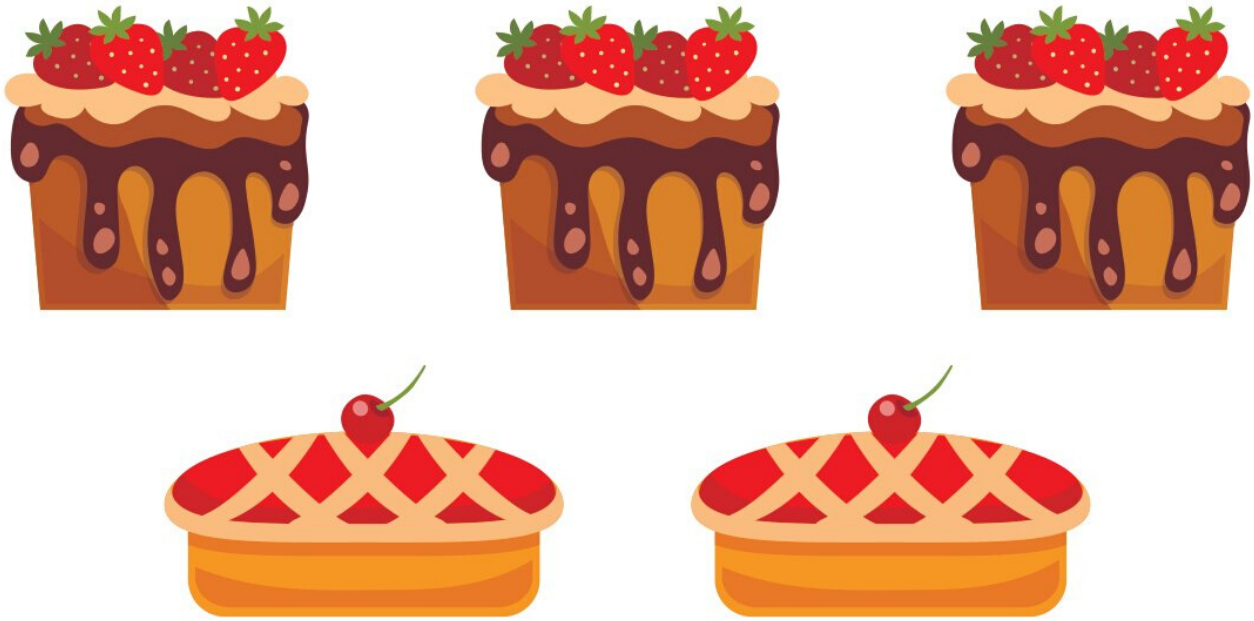

Сладкарят направи 3 торти и 2 сладкиша. Колко общо неща направи?

Маша имаше един жълт балон, След това си купи още четири сини. Колко общо балона има Маша?

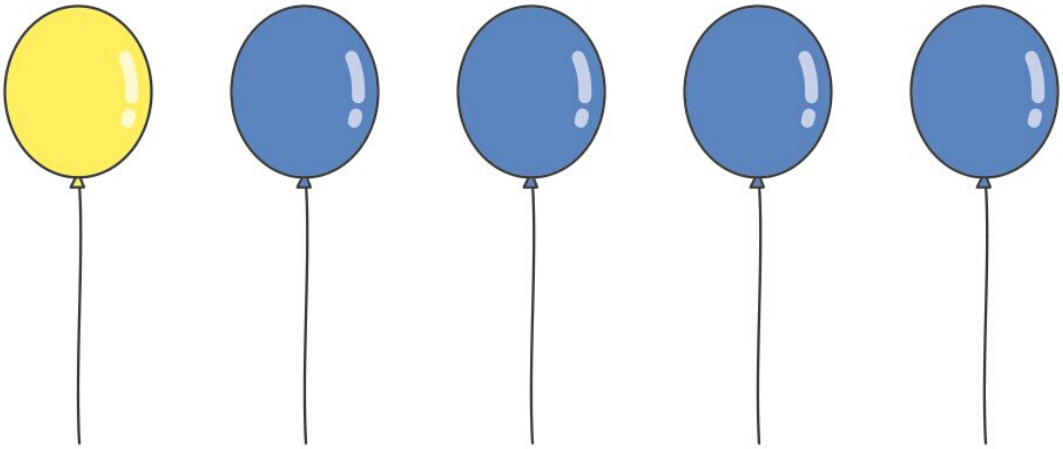

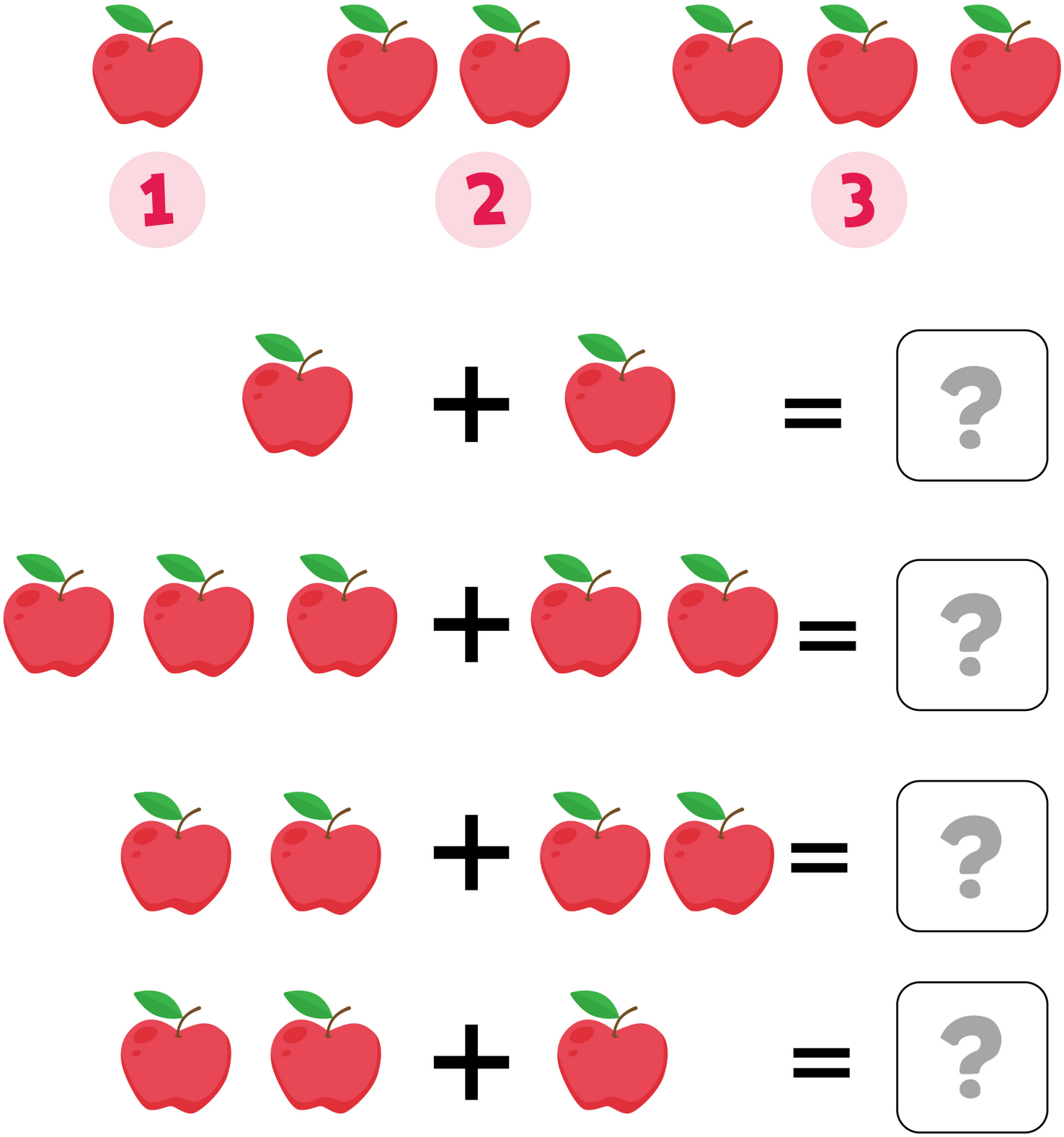

2 4 5 3

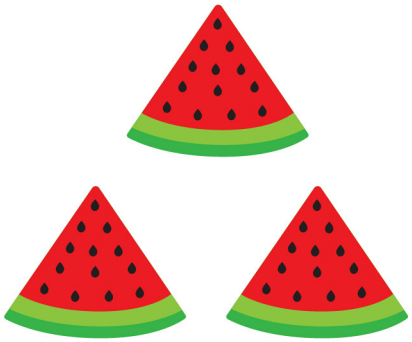

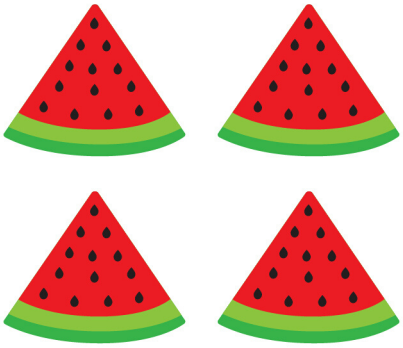

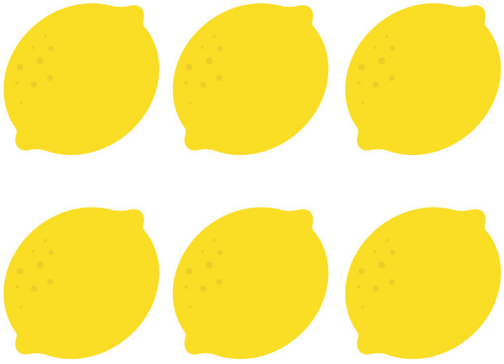

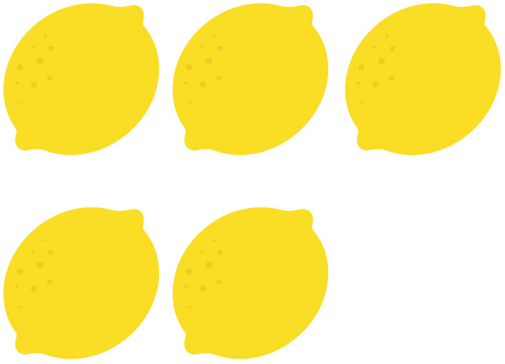

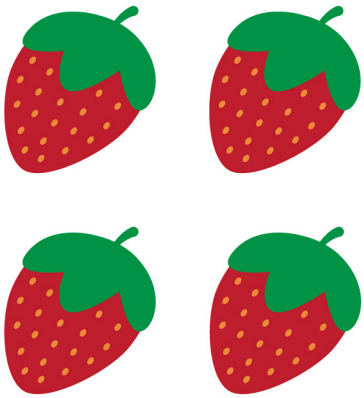

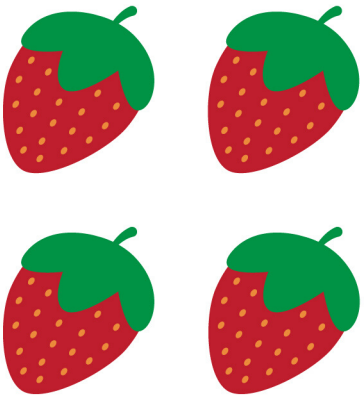

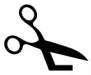

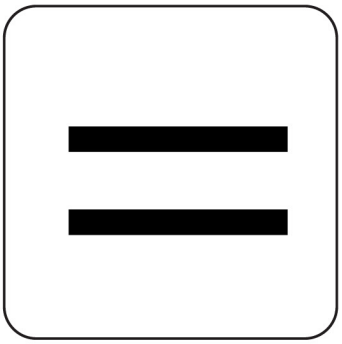

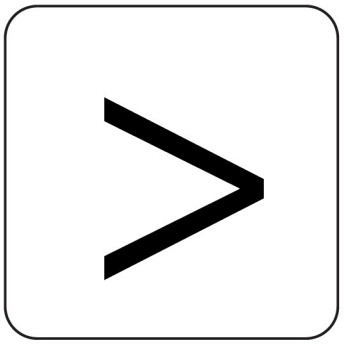

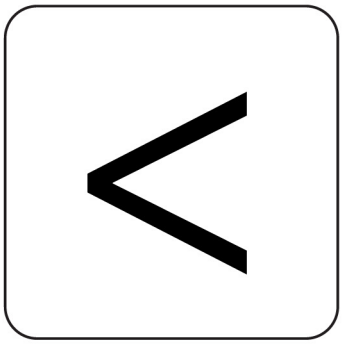

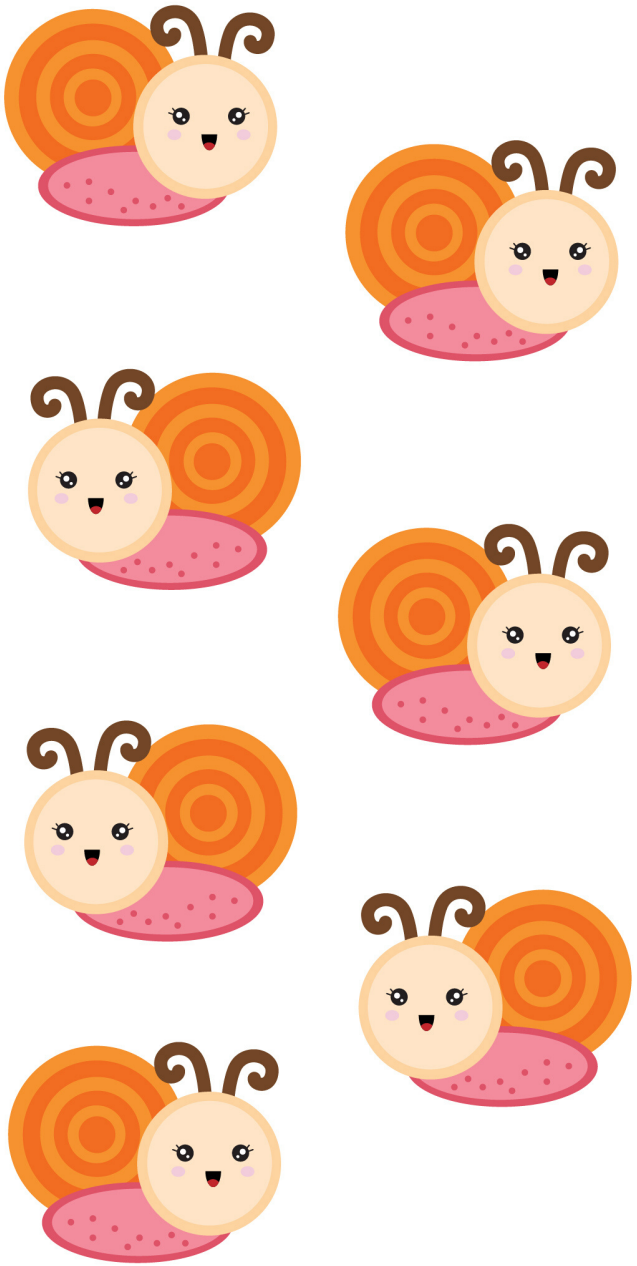

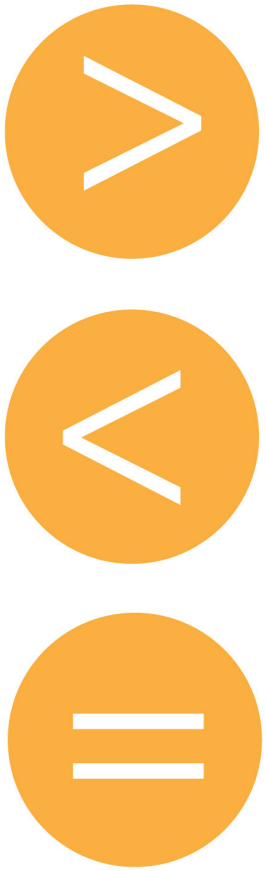

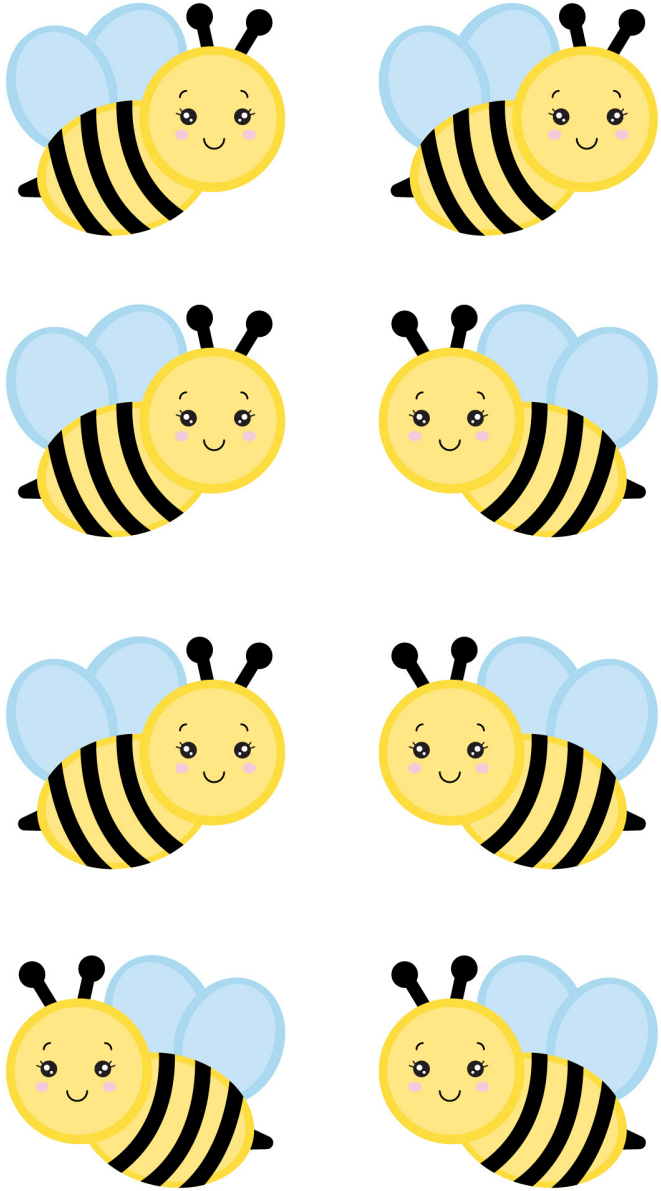

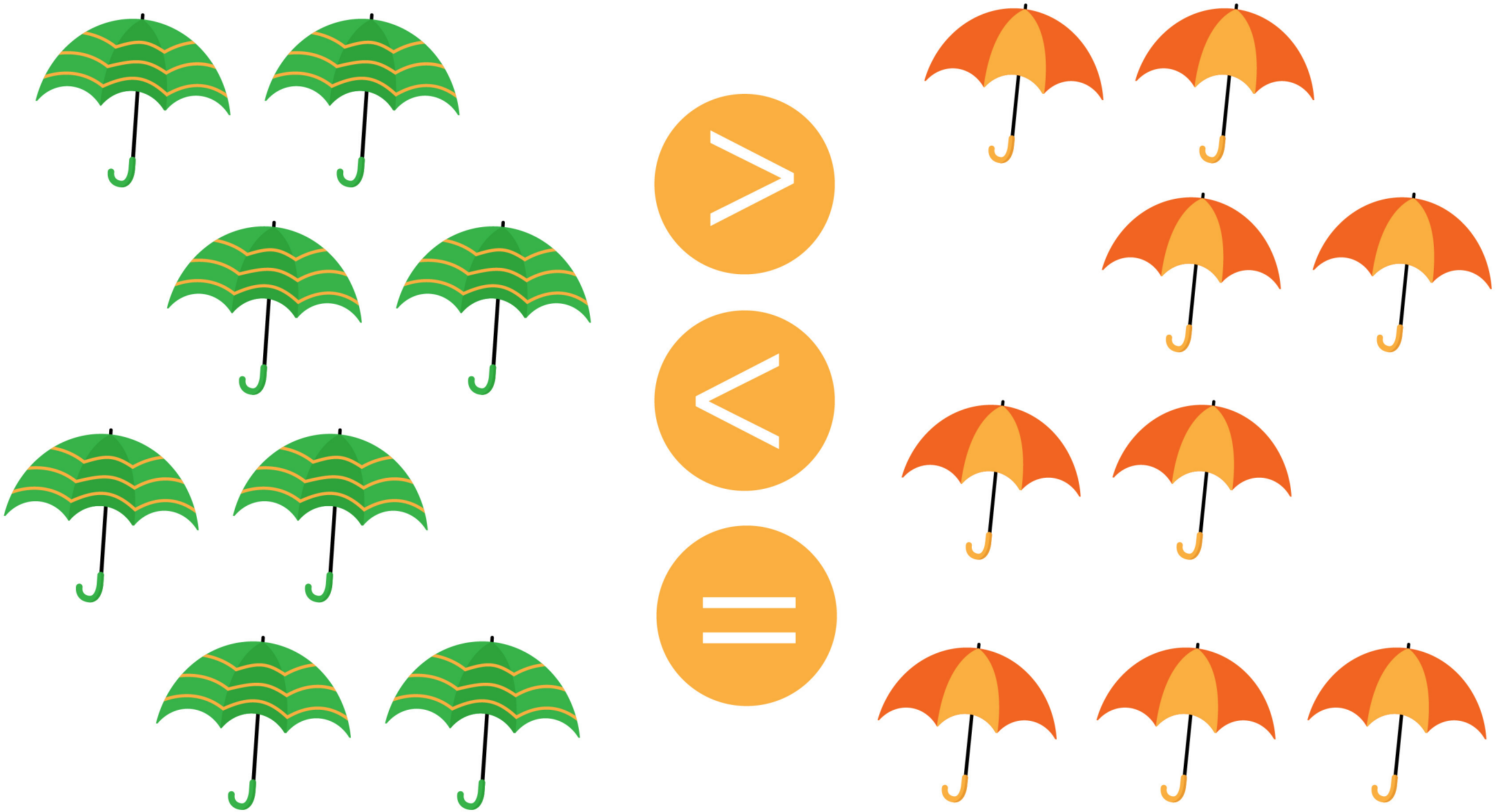

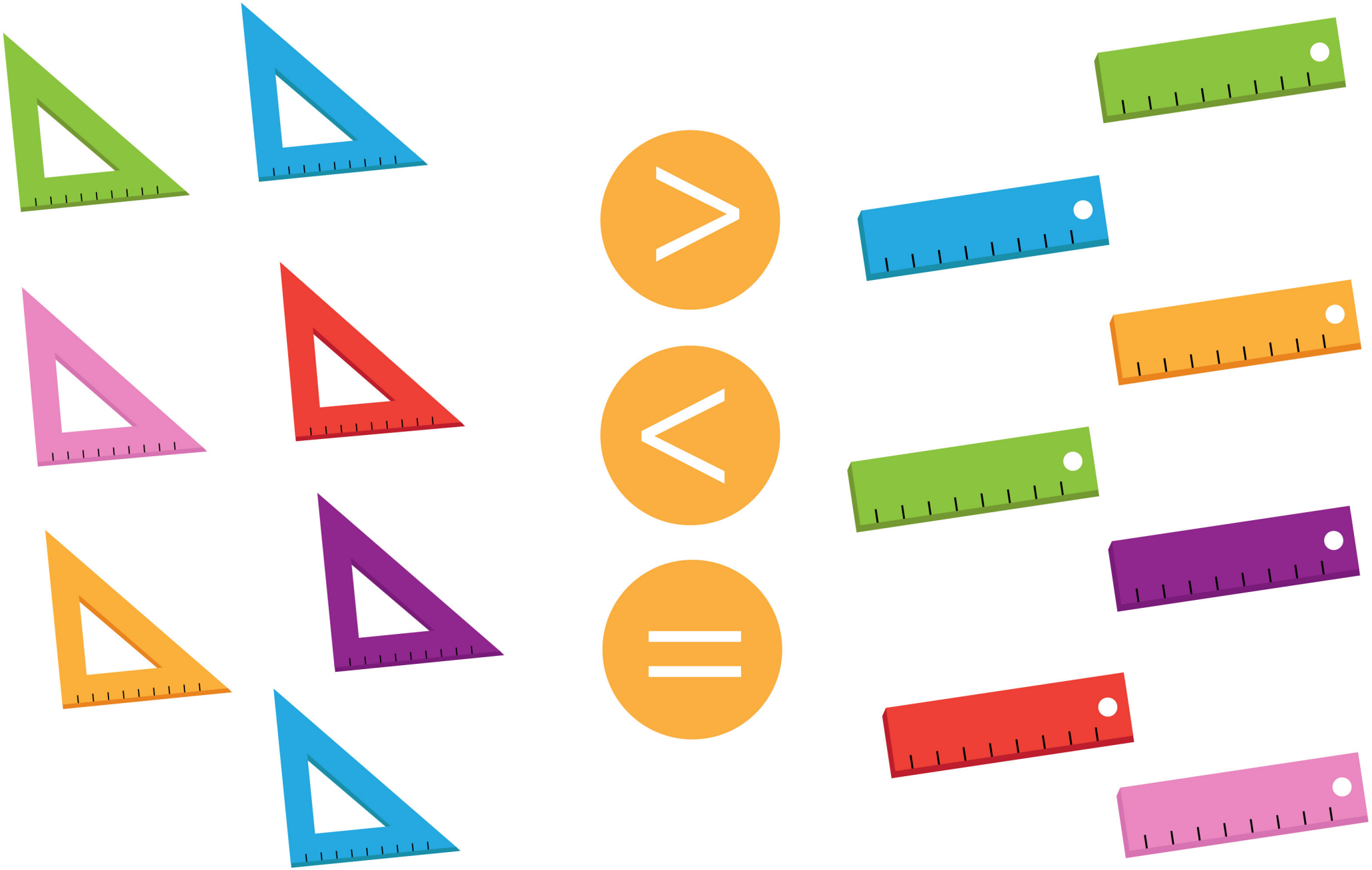

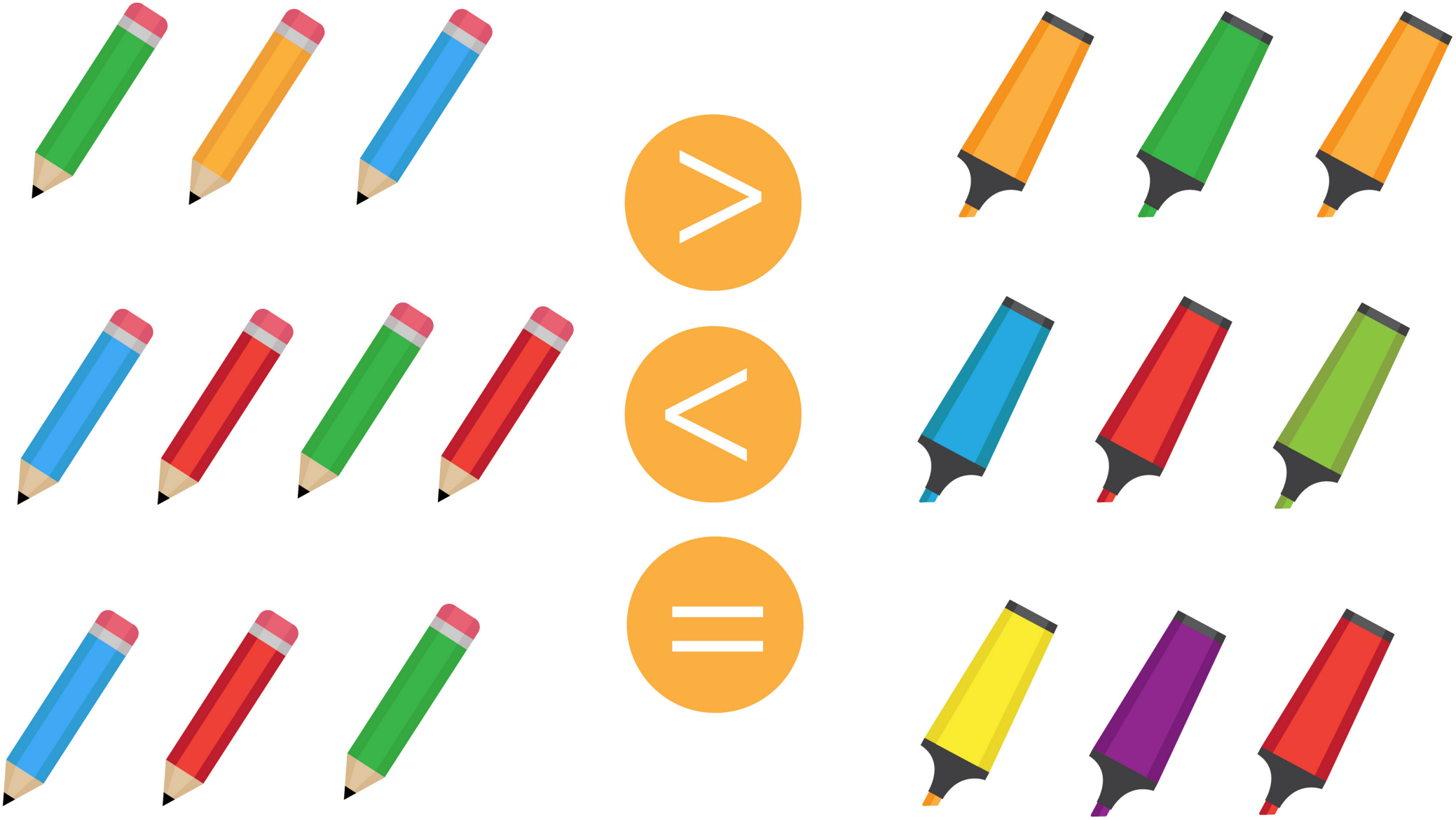

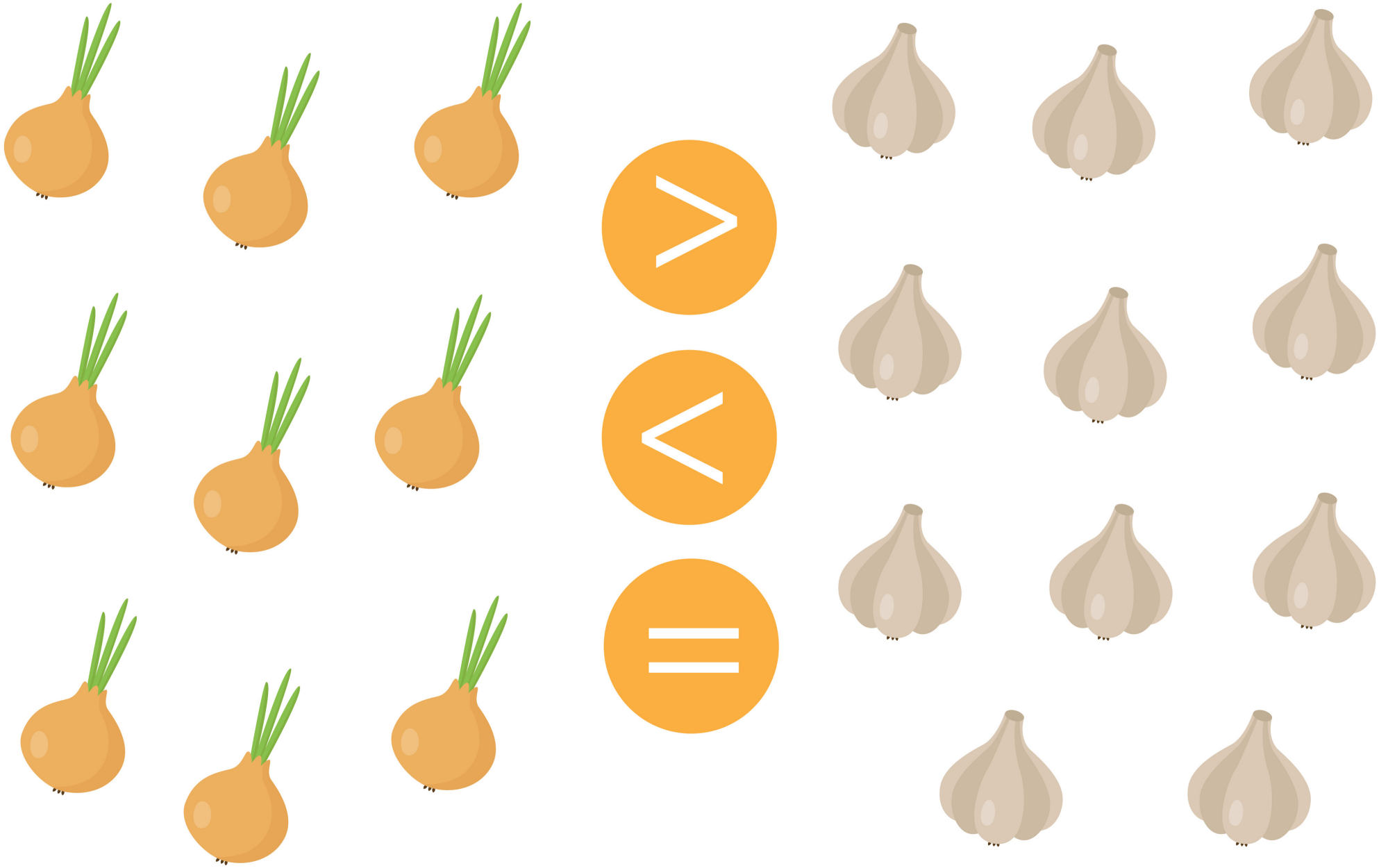

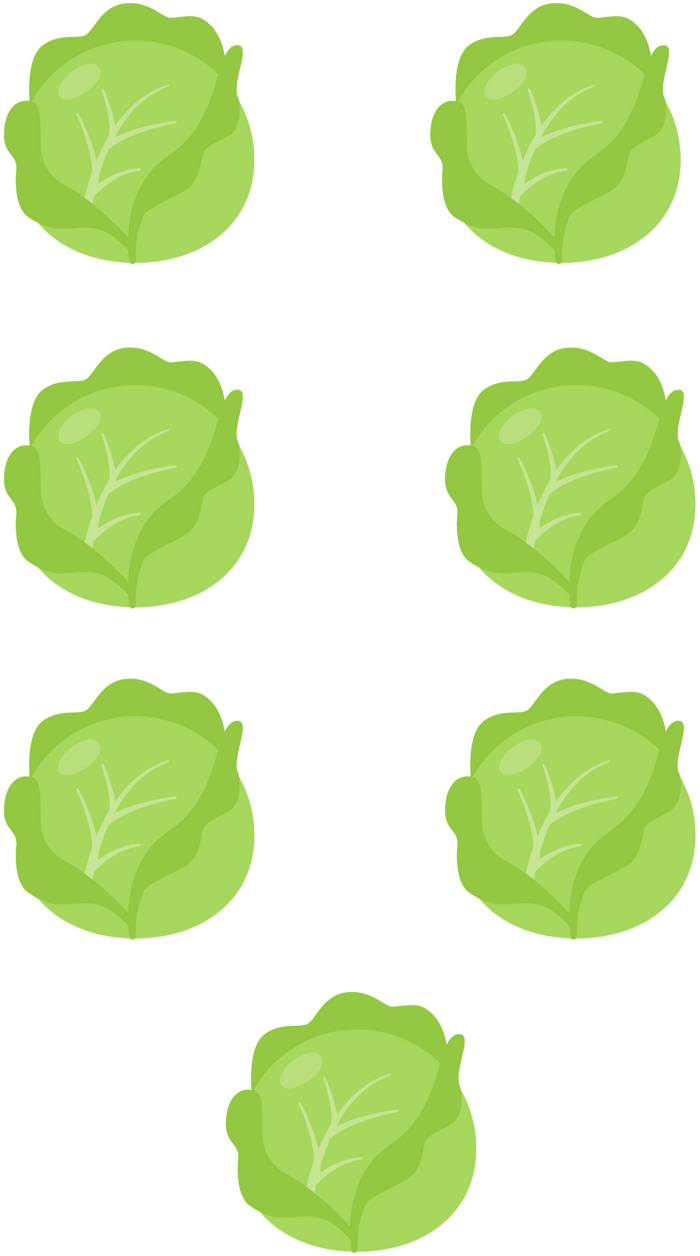

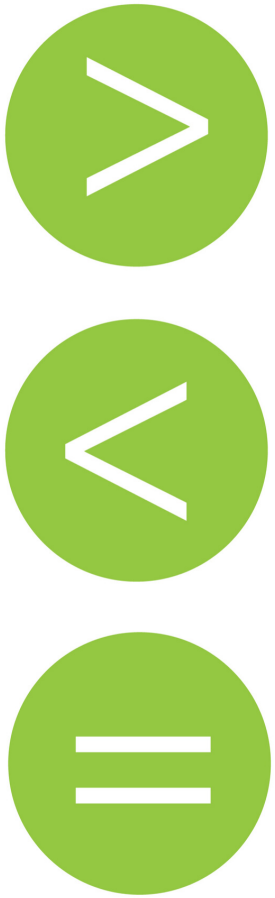

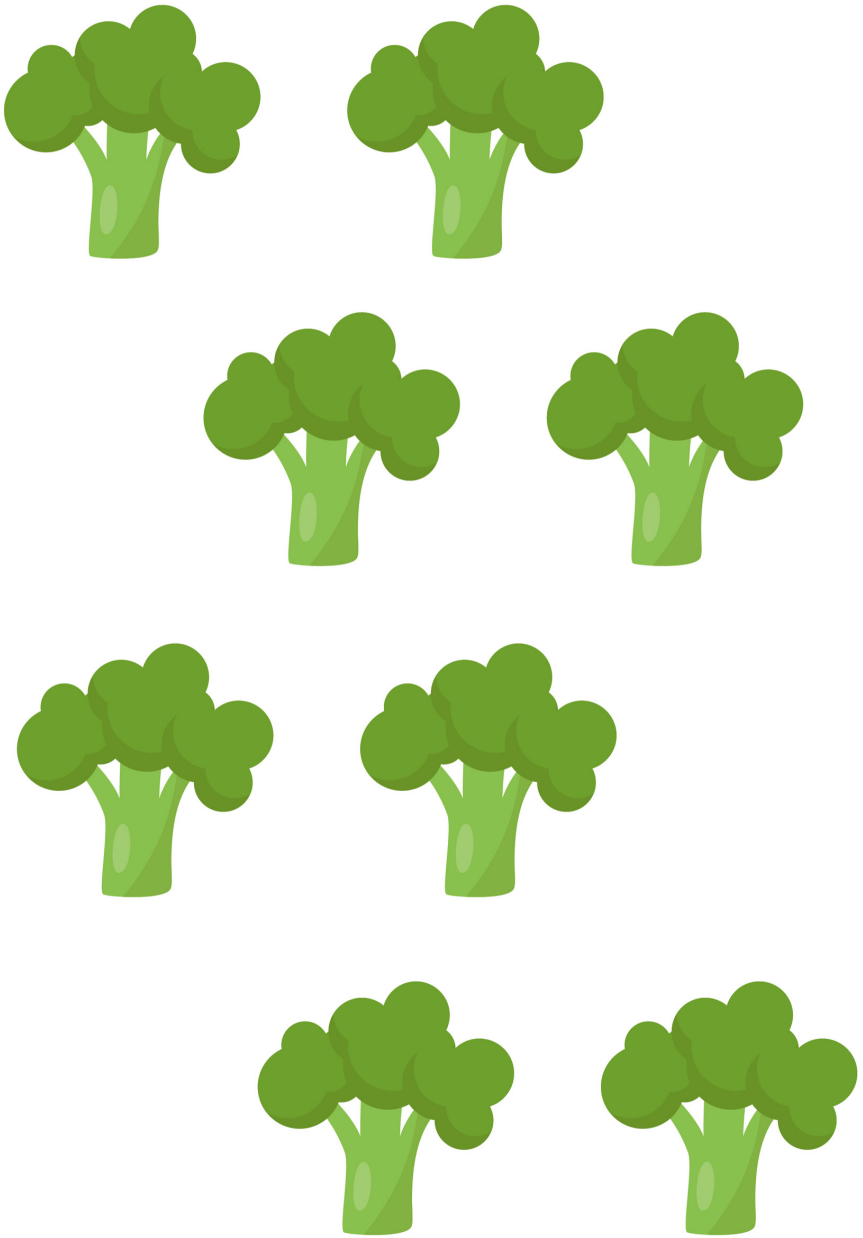

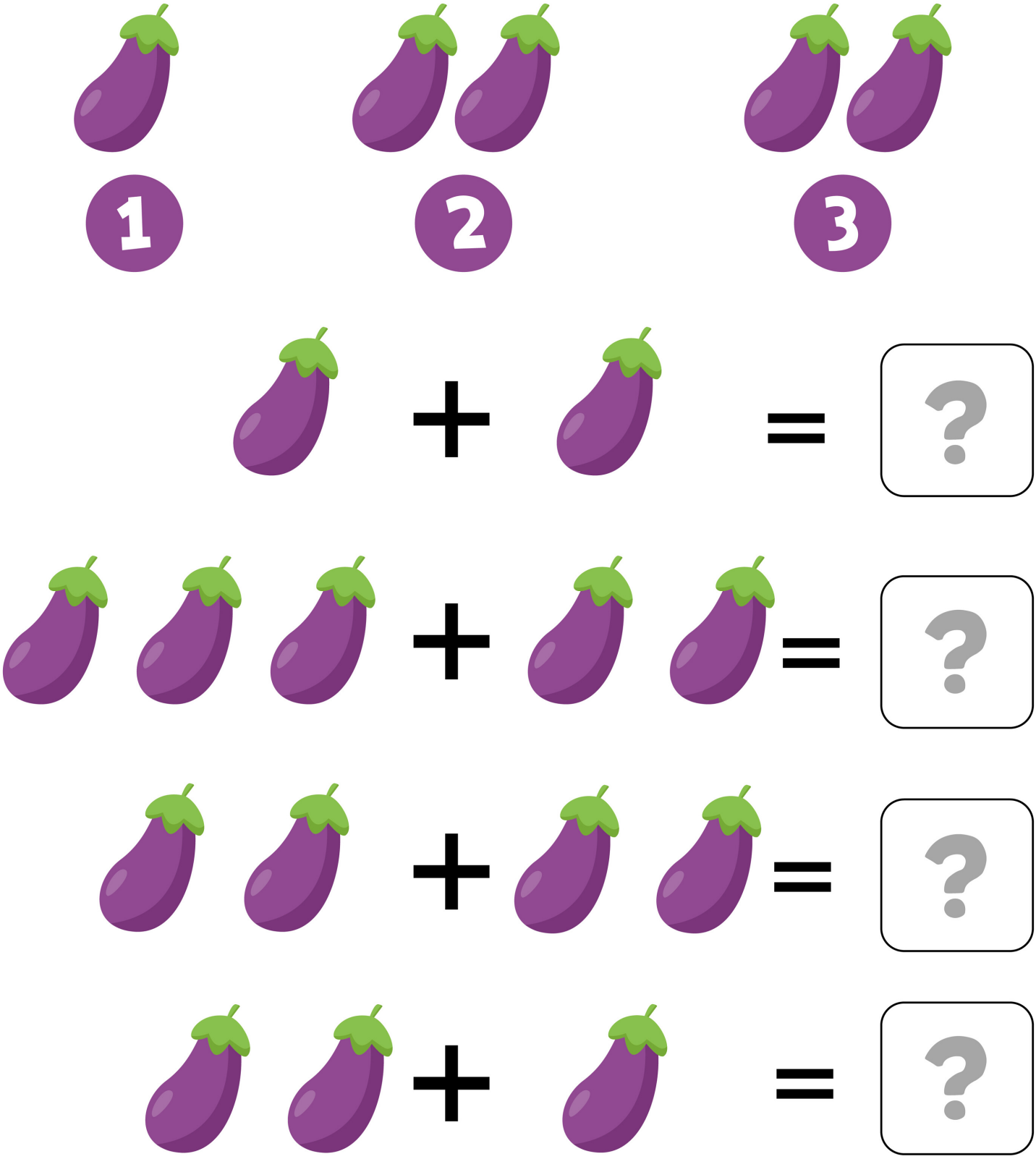
1
2
3
+
=
?
+
=
?
+
=
?
+
=
?

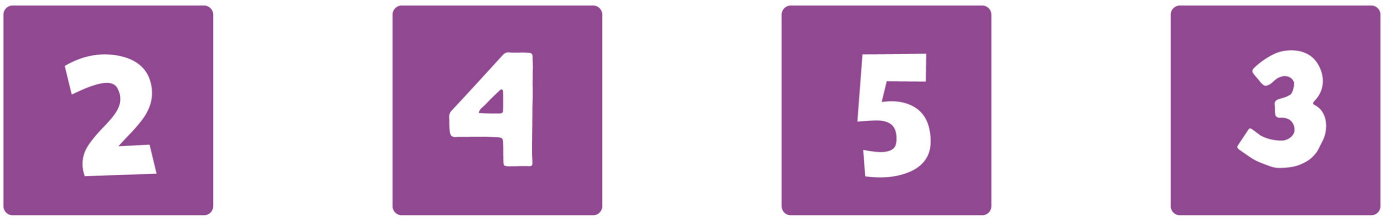
2
4
5
3

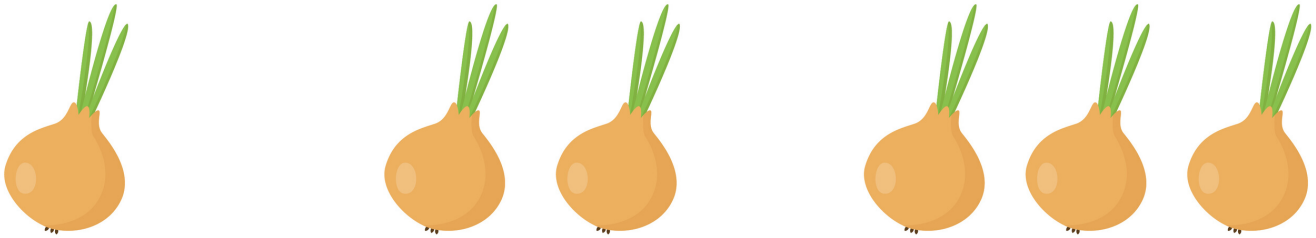

1 2 3

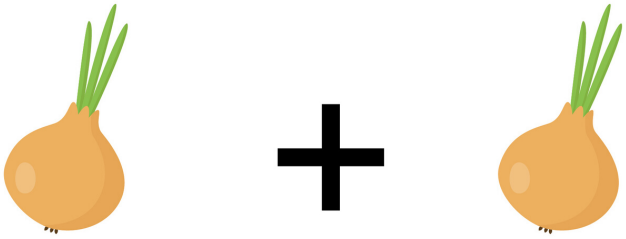

= ?

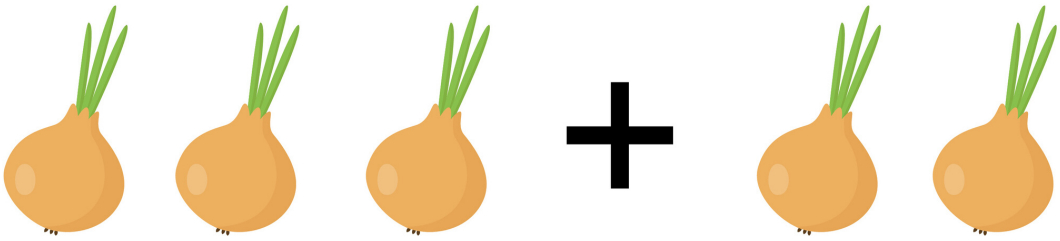

= ?

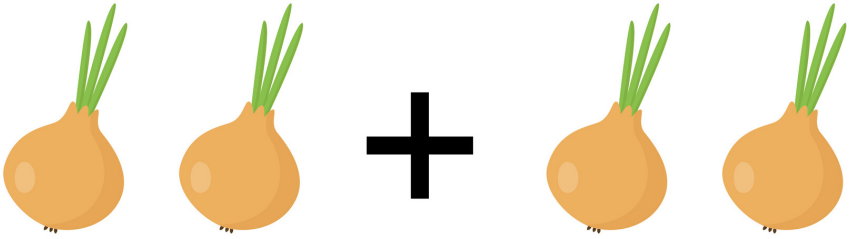

= ?

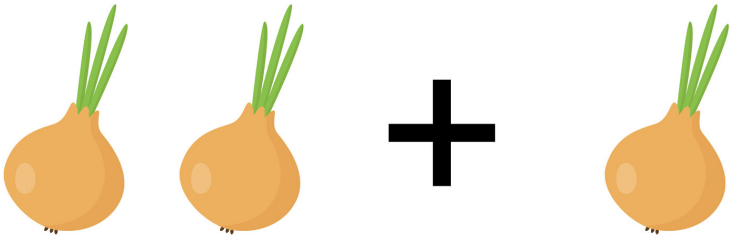

= ?

3 5 4 2

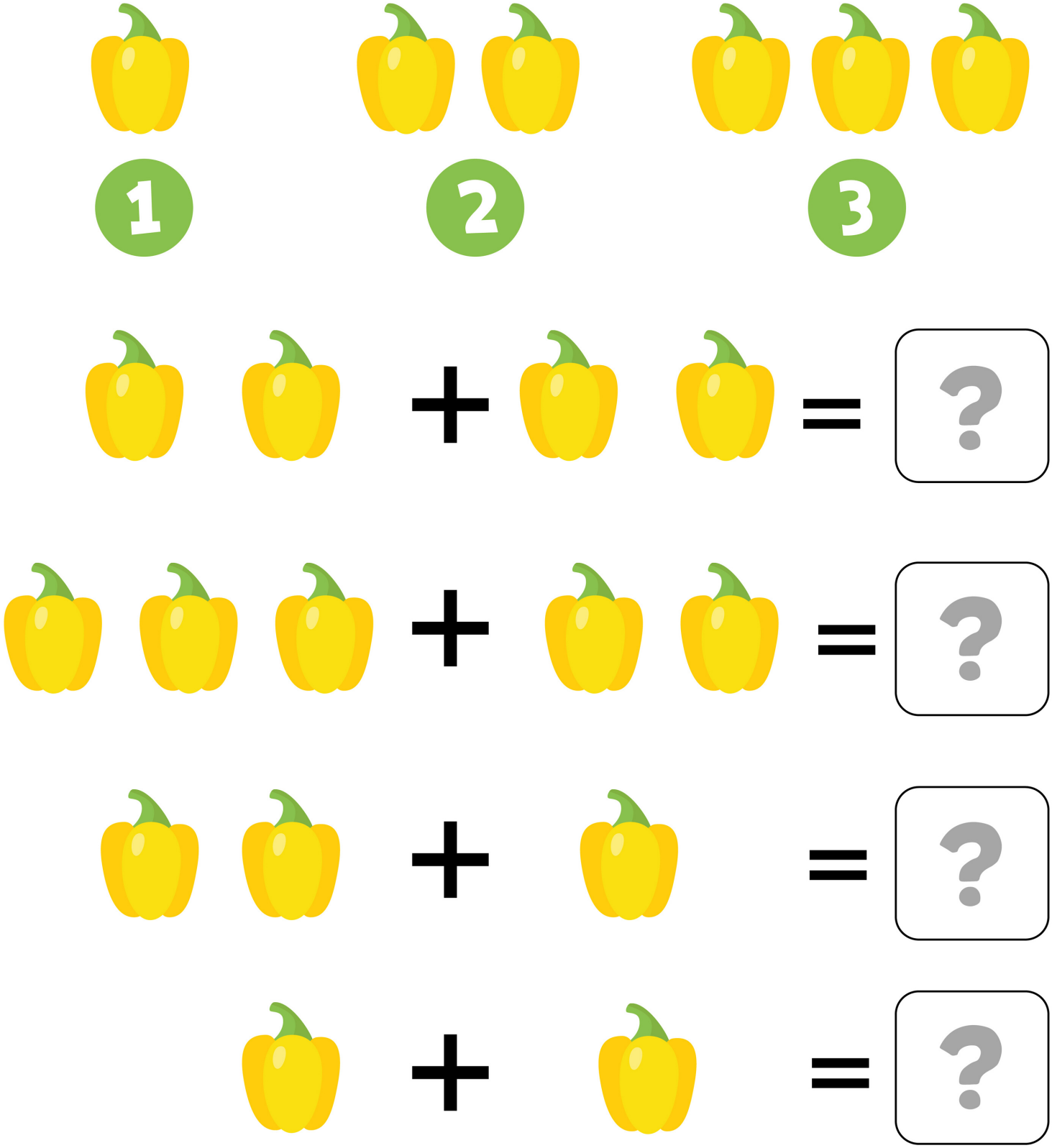
1

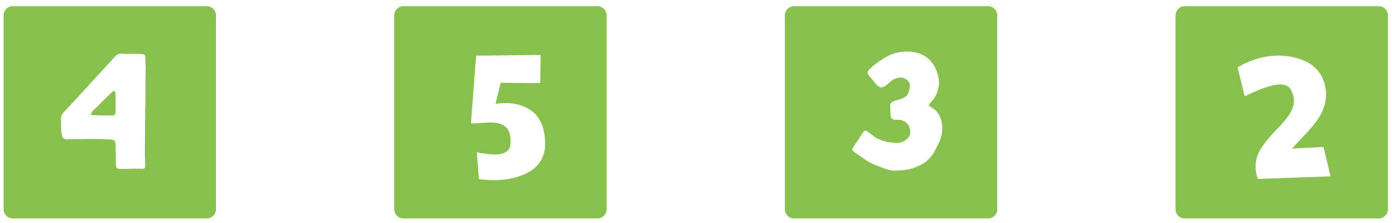

2
3
+
=
?
+
=
?
+
=
?
+
=
?

4
5
3
2

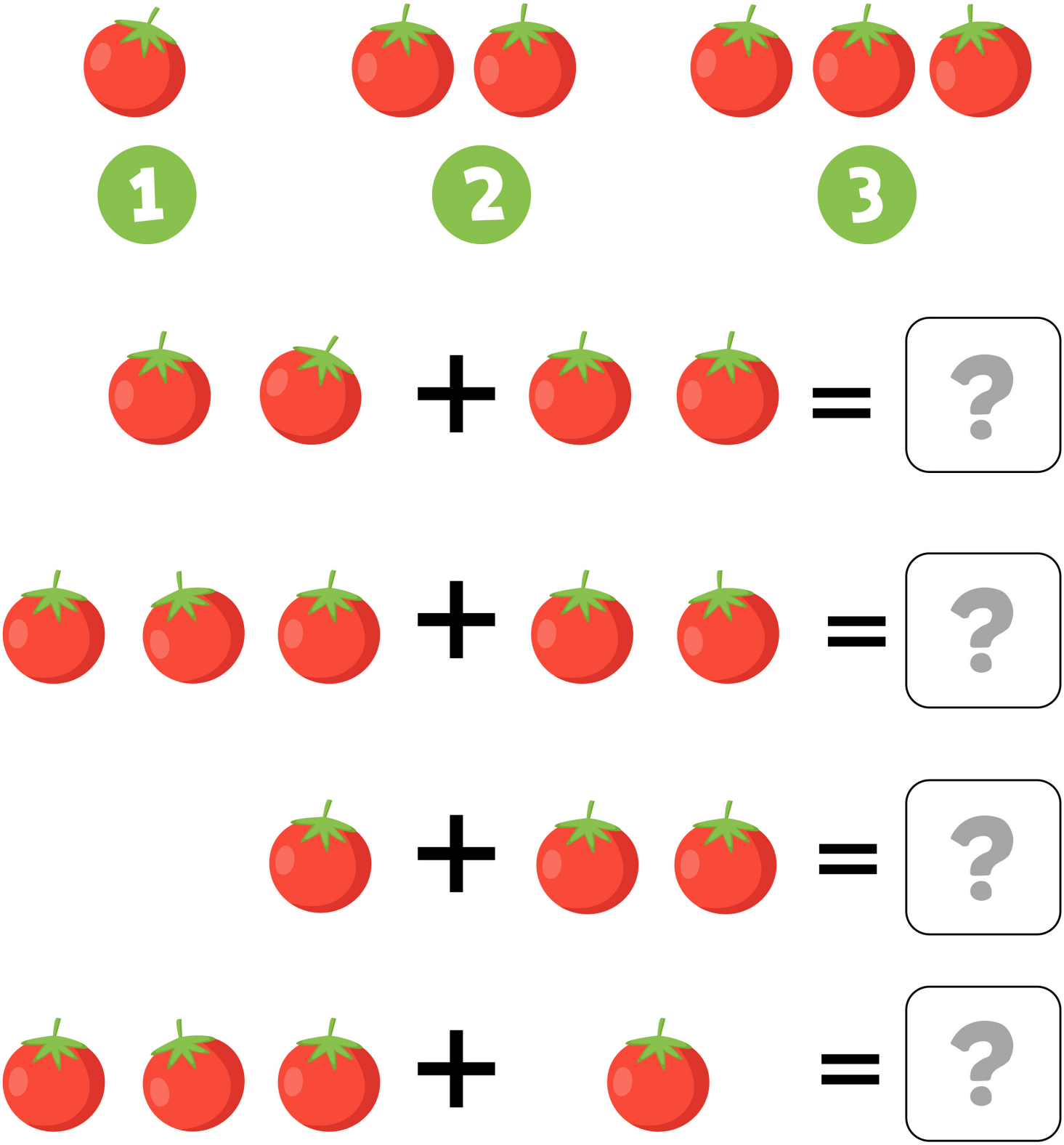

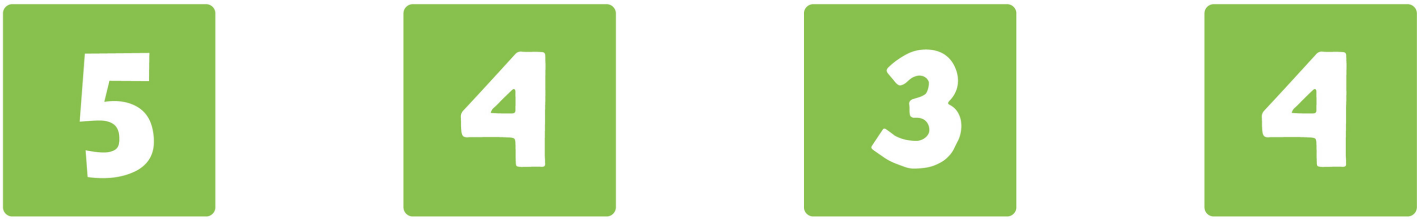

1
2
3
+
=
?
+
=
?
+
=
?
+
=
?

5
4
3
4

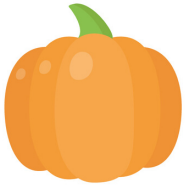 = 1 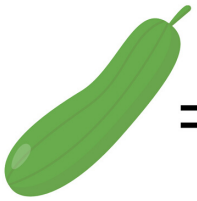 = 2 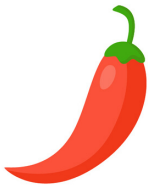 = 3 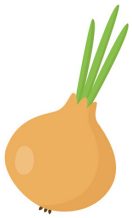 = 4

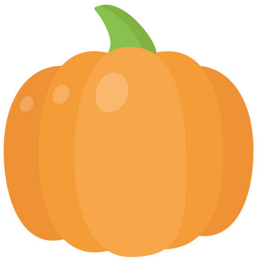 + 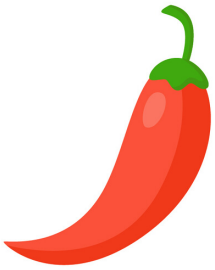 =

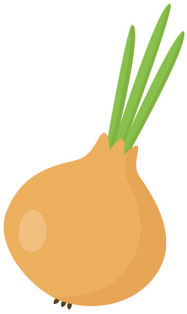 + 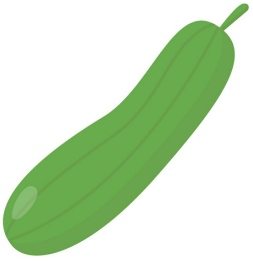 =

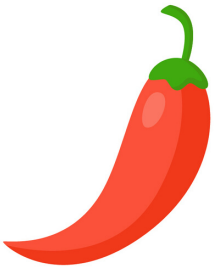 + 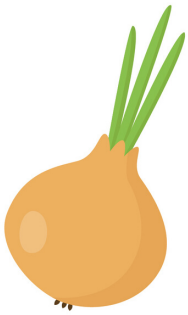 =

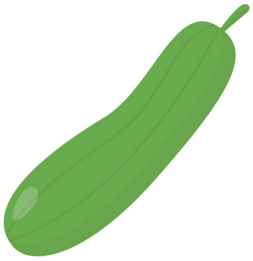 + 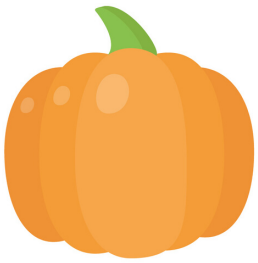 =

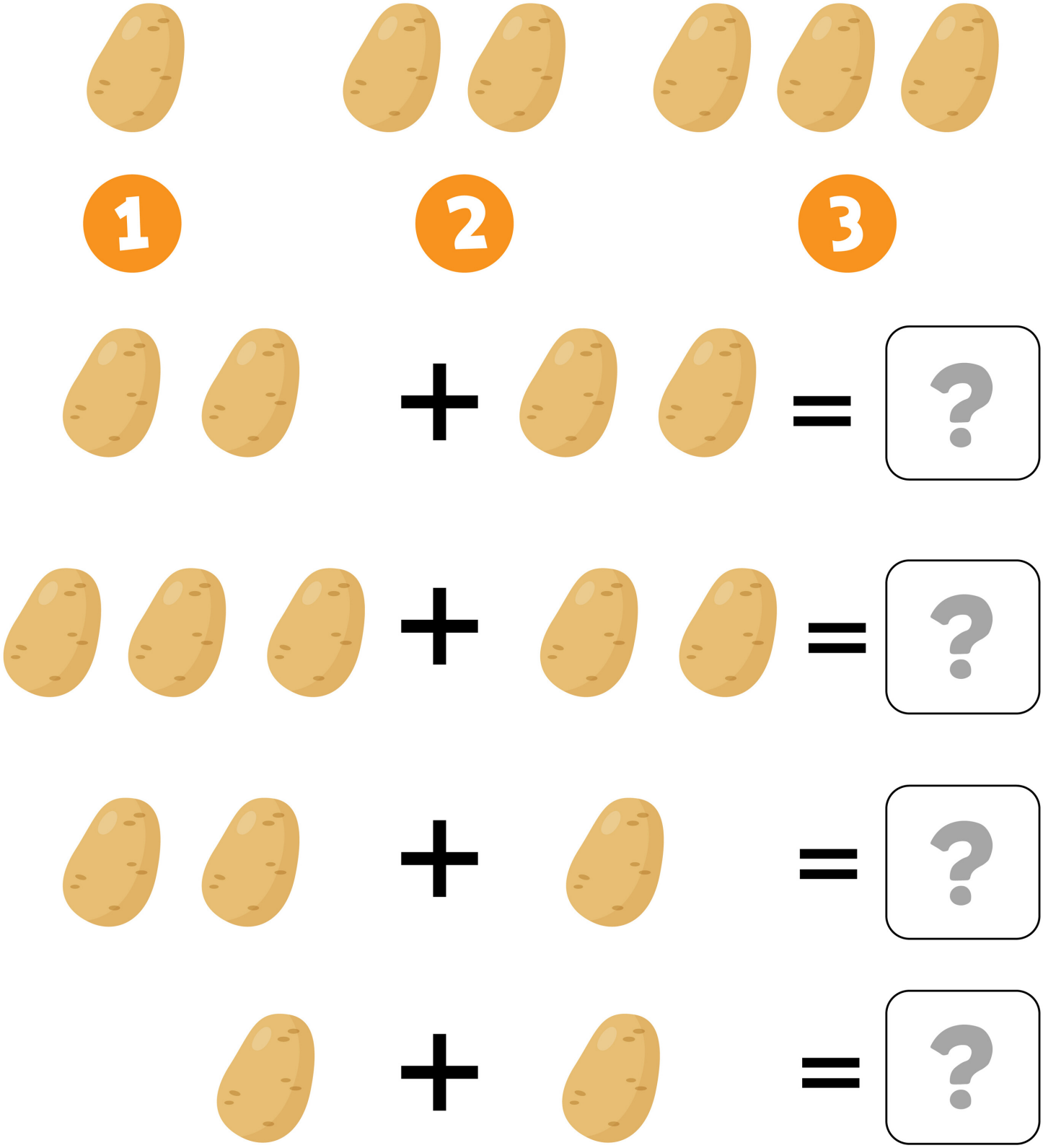
1
2
3
+
=
?
+
=
?
+
=
?
+
=
?

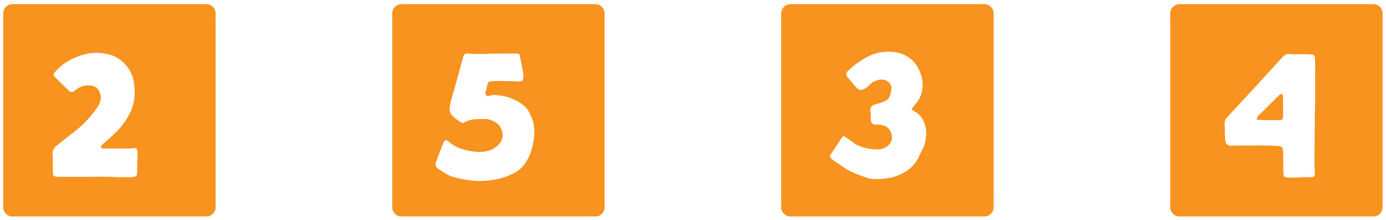
2
5
3
4

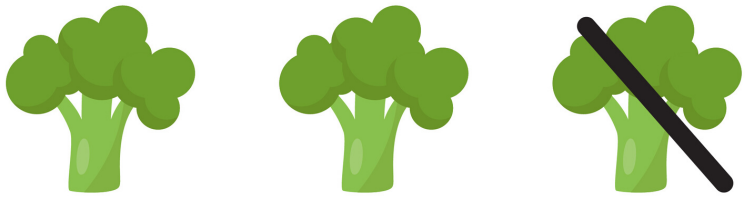

3 - 1 = 2

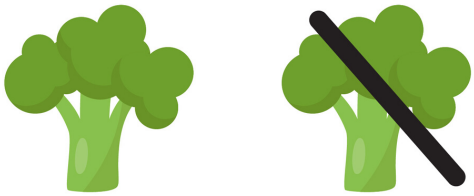

2 - 1 = ?

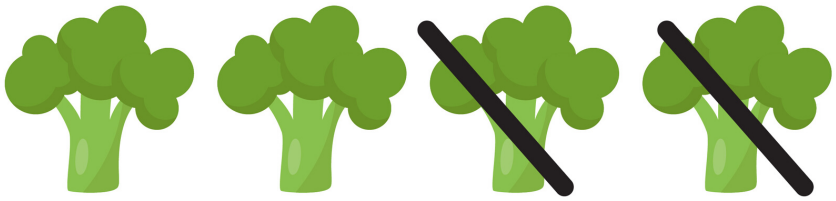

4 - 2 = ?

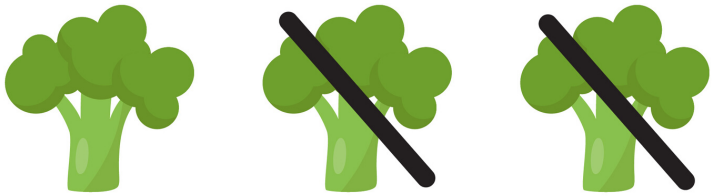

3 - 2 = ?

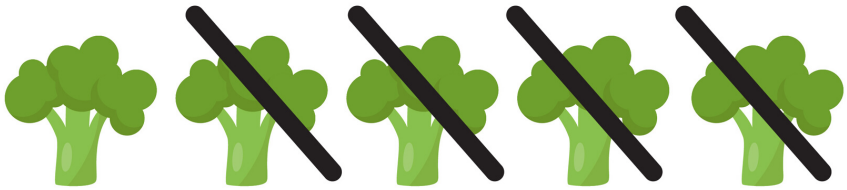

5 - 4 = ?

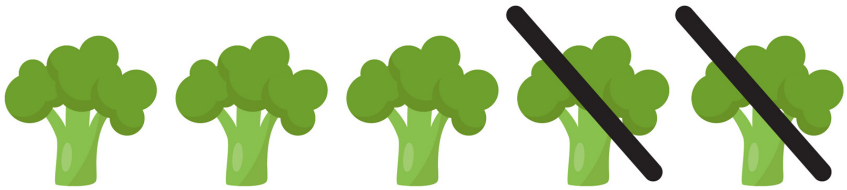

5 - 2 = ?

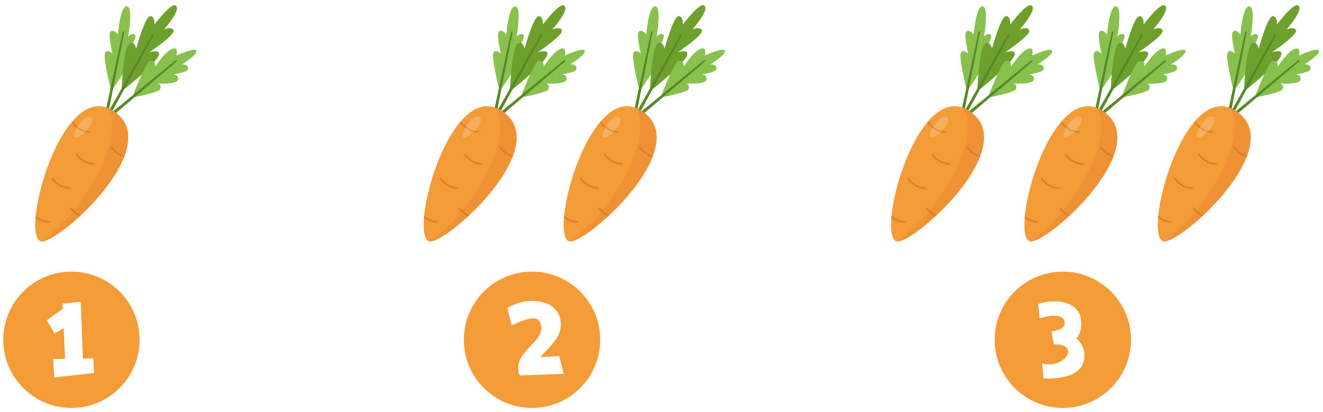
1
2
3

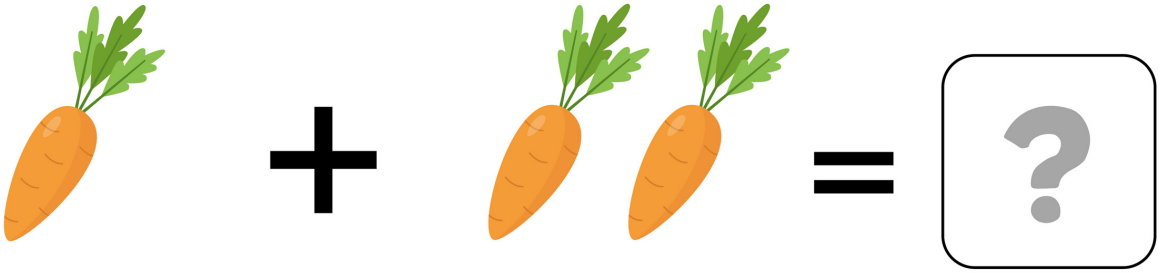

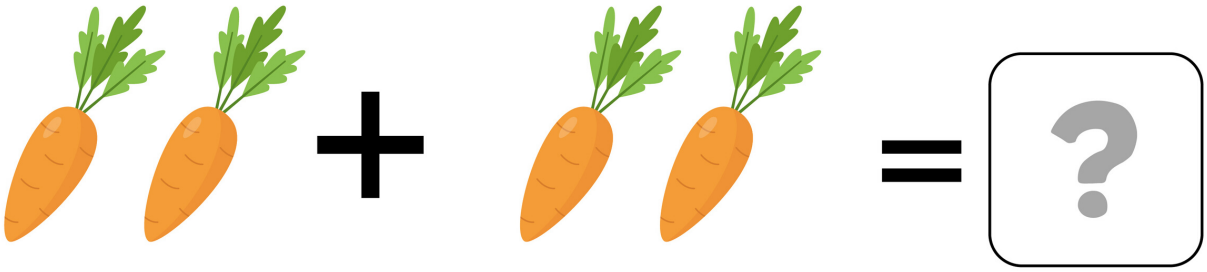

+
=
?

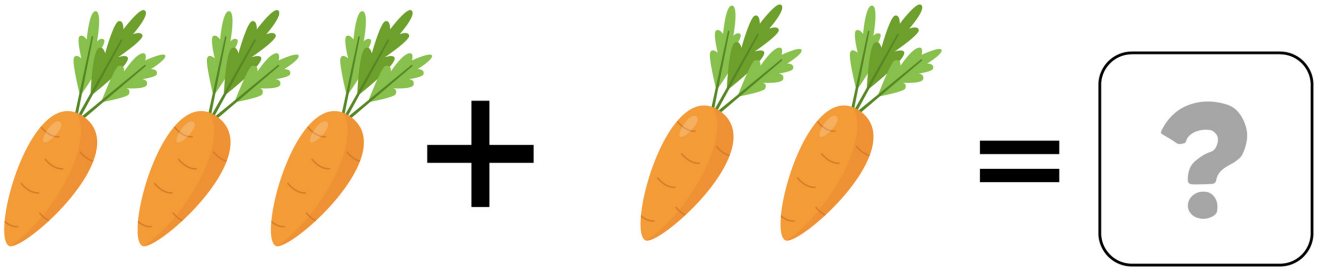

+
=
?

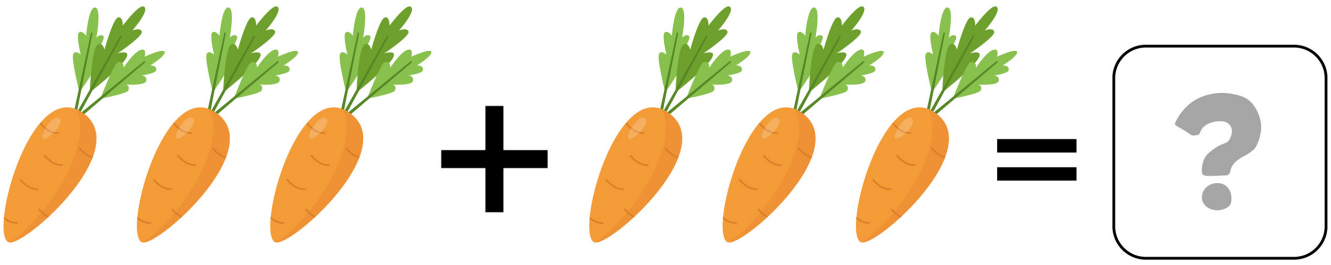

+
=
?

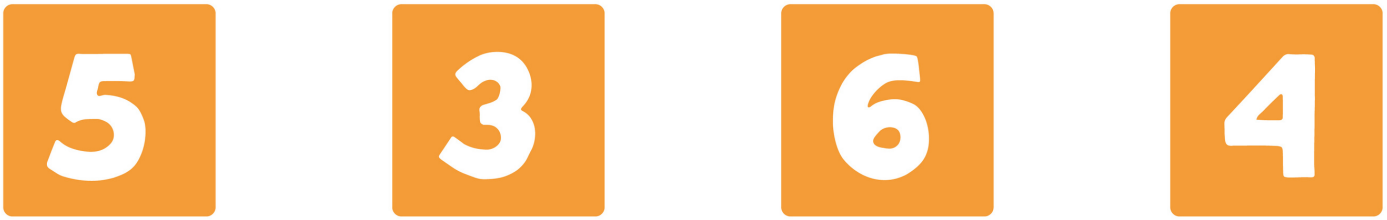

+
=
?

5
3
6
4

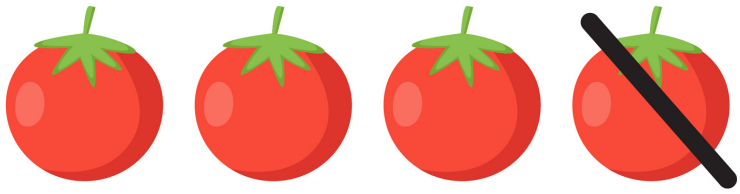

4 - 1 = 3

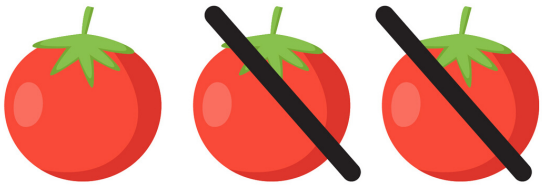

3 - 2 = ?

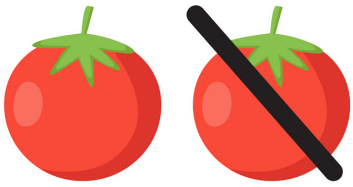

2 - 1 = ?

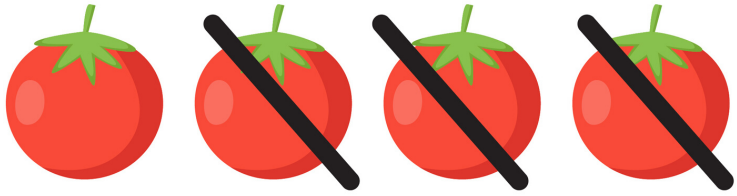

4 - 1 = ?

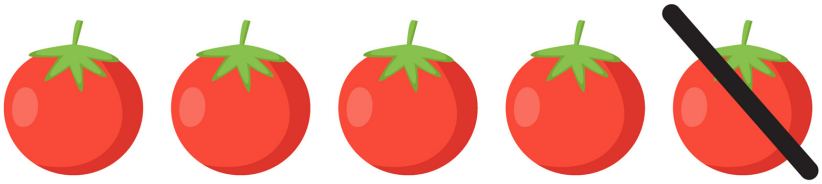

5 - 1 = ?

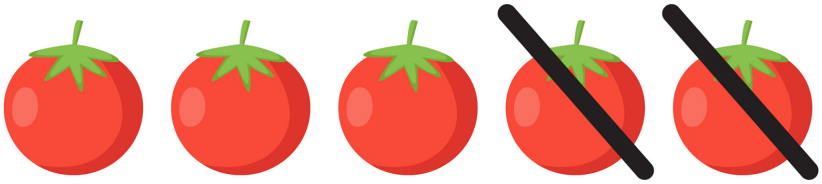

5 - 2 = ?

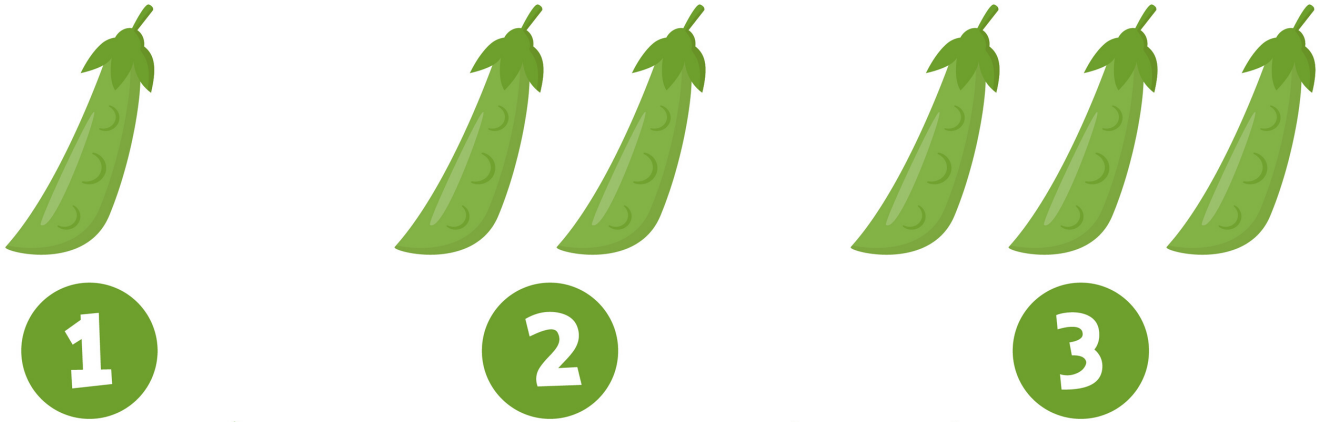

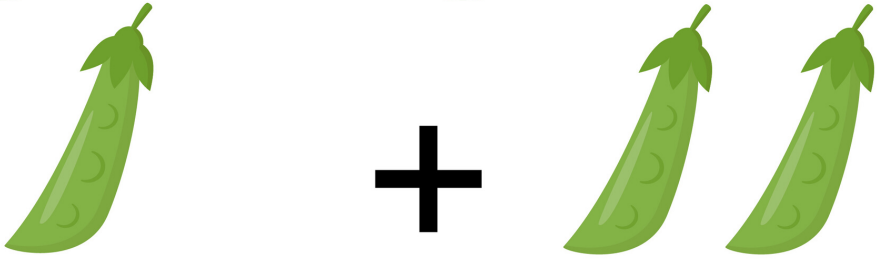

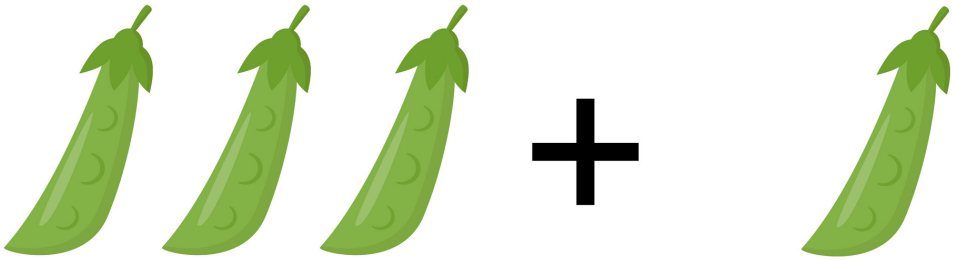

?

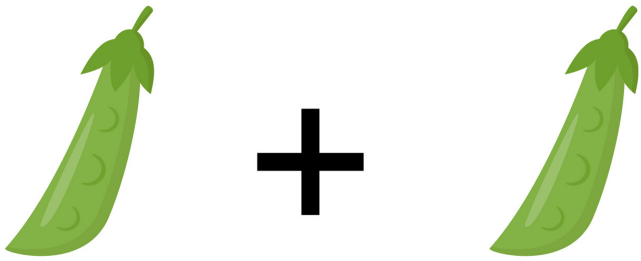

?

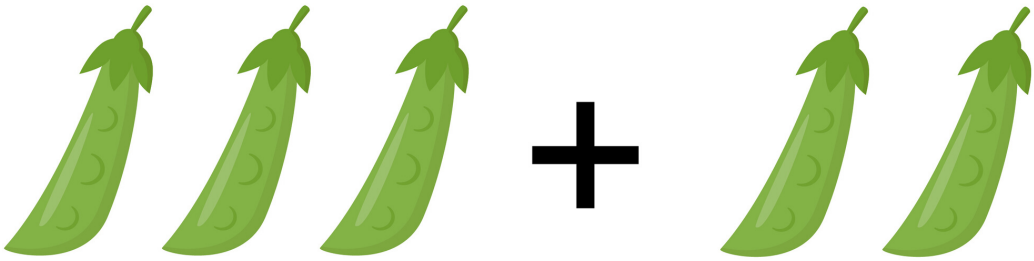

?

?

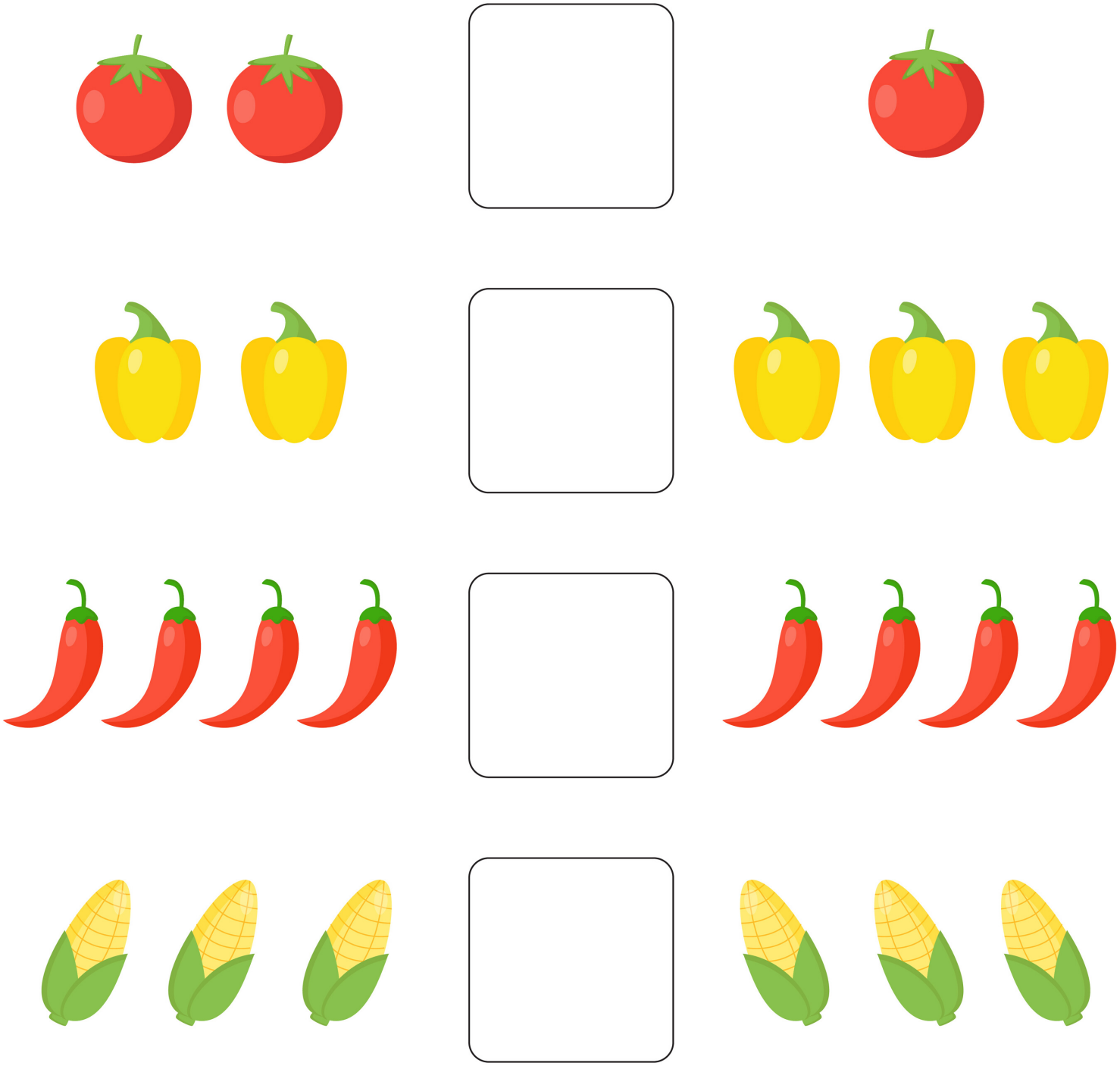

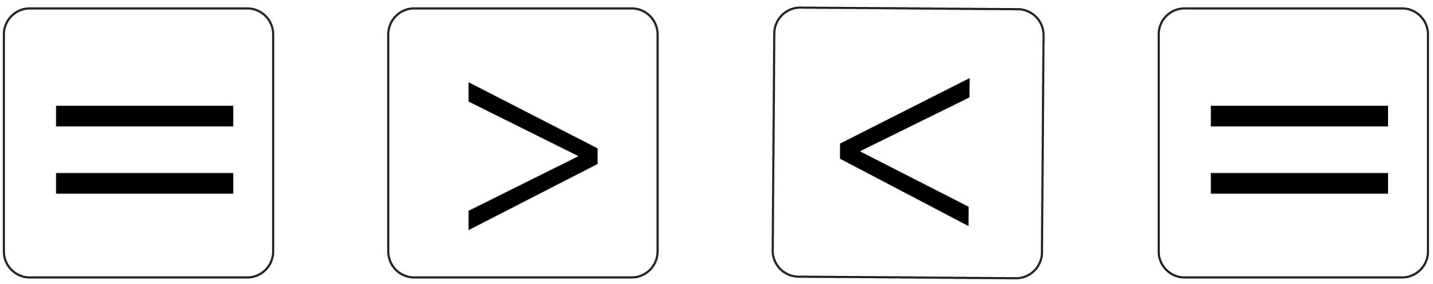

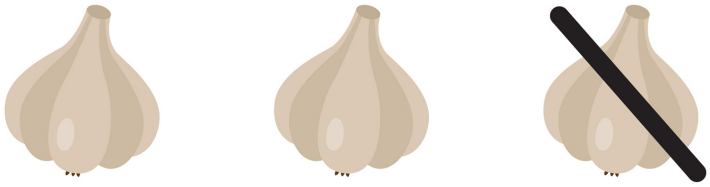

3 5 2 4

3 - 1 = 2

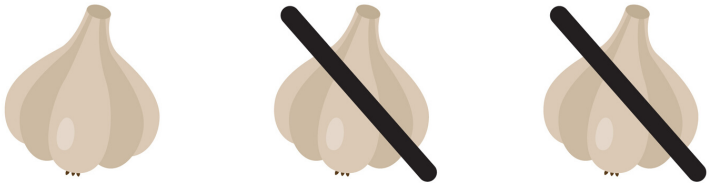

3 - 2 = ?

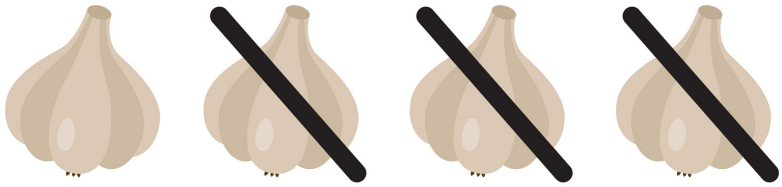

4 - 3 = ?

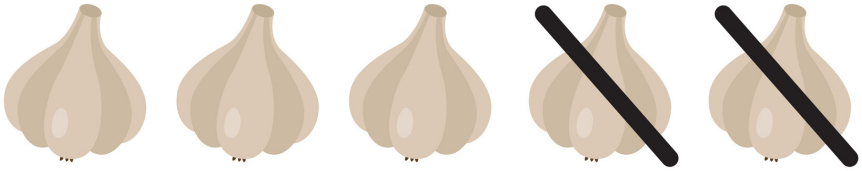

5 - 2 = ?

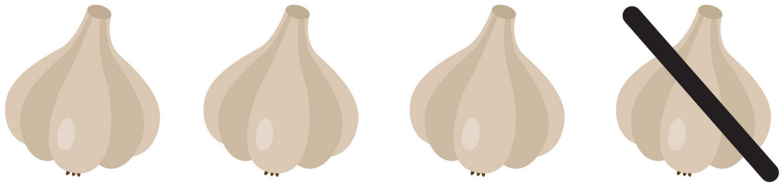

4 - 1 = ?

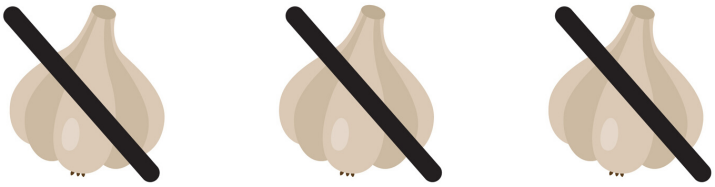

3 - 3 = ?

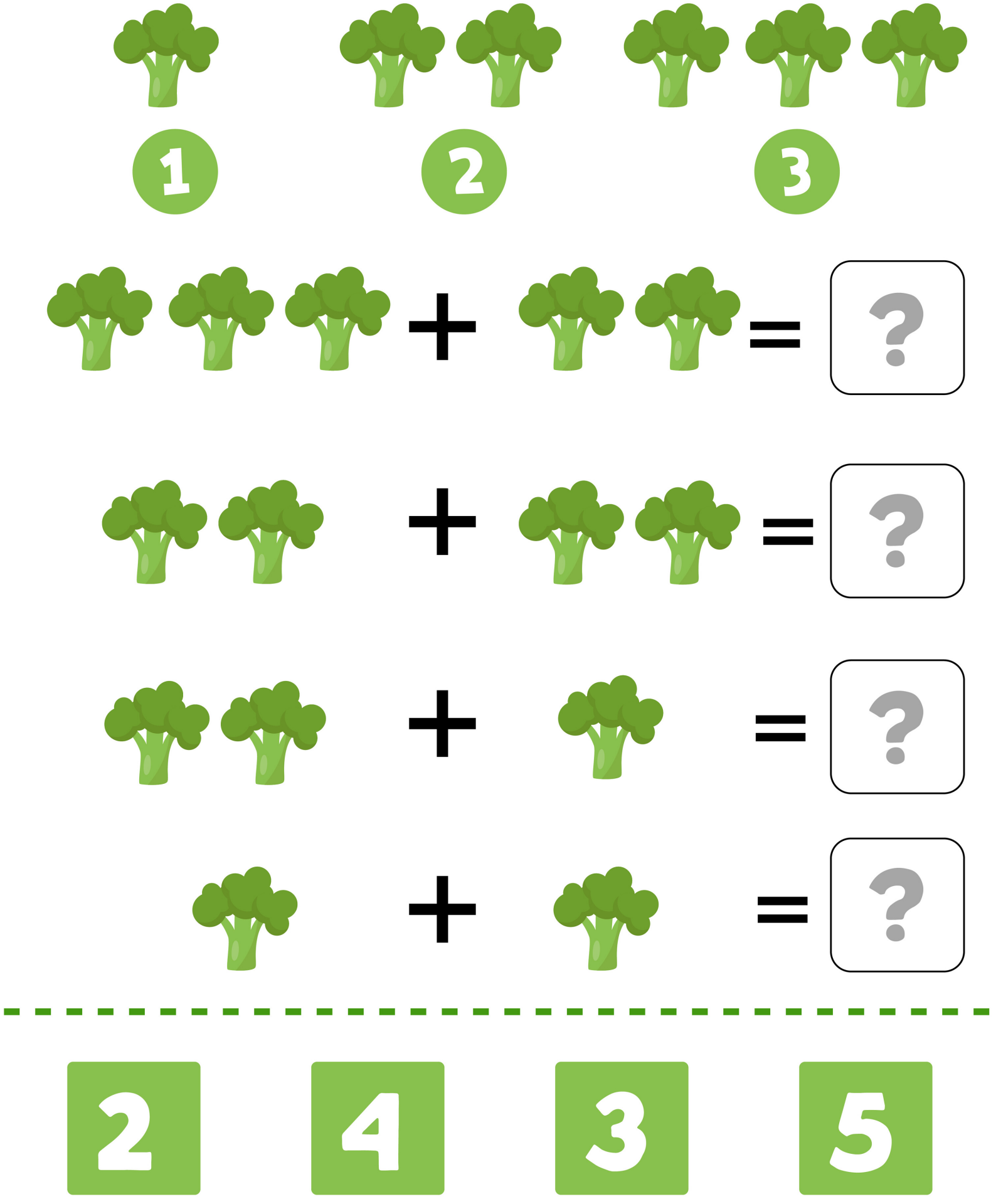
1
2
3
+
=
?
+
=
?
+
=
?
+
=
?
2
4
3
5

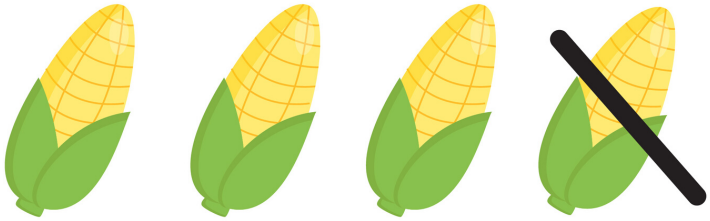

4 - 1 = 3

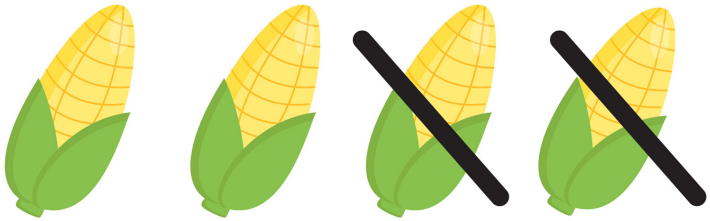

4 - 2 = ?

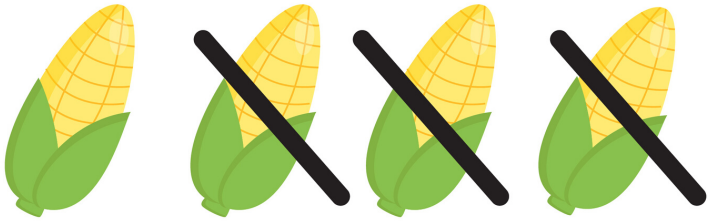

4 - 3 = ?

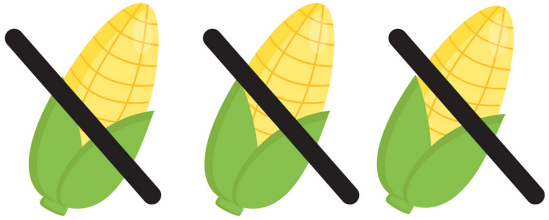

3 - 3 = ?

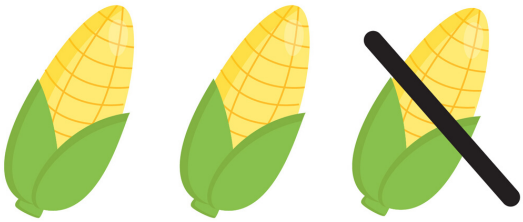

3 - 1 = ?

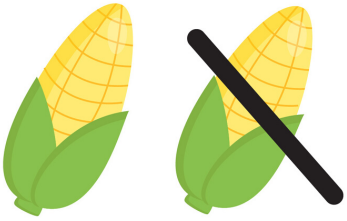

2 - 1 = ?

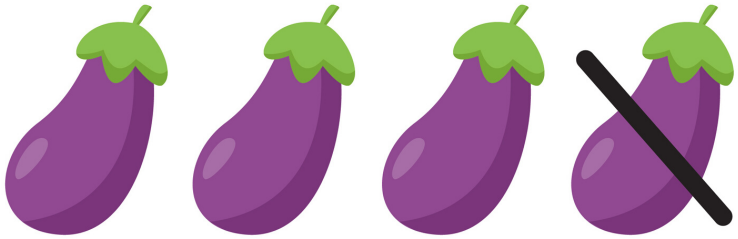

4 - 1 = 3

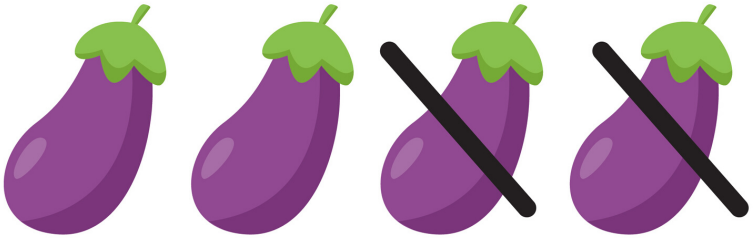

4 - 2 = ?

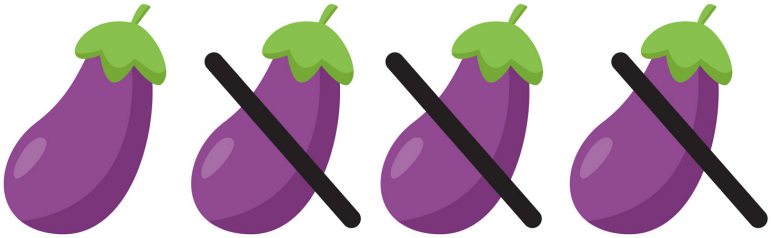

4 - 3 = ?

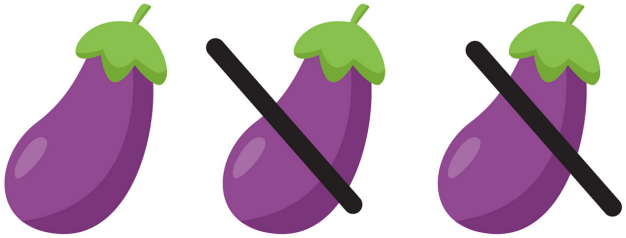

3 - 2 = ?

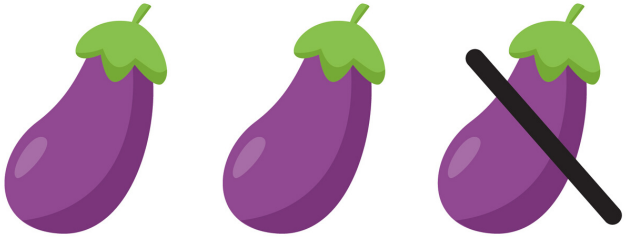

3 - 1 = ?

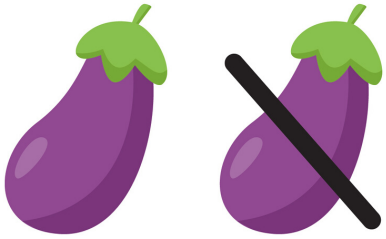

2 - 1 = ?

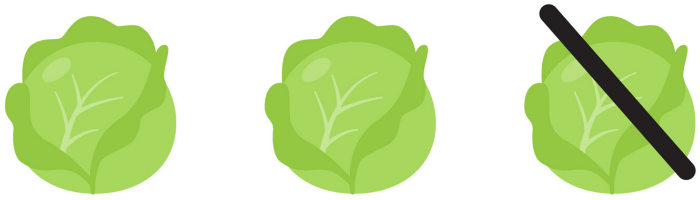

3 - 1 = 2

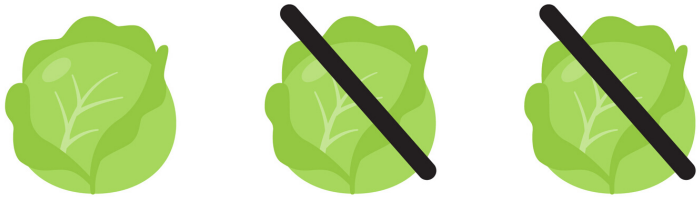

3 - 2 = ?

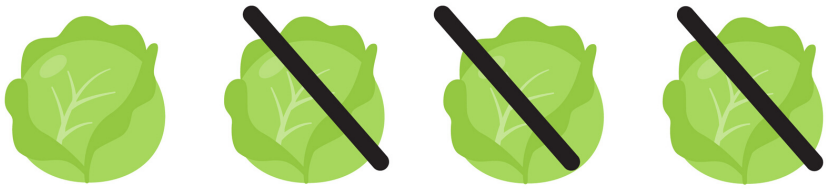

4 - 3 = ?

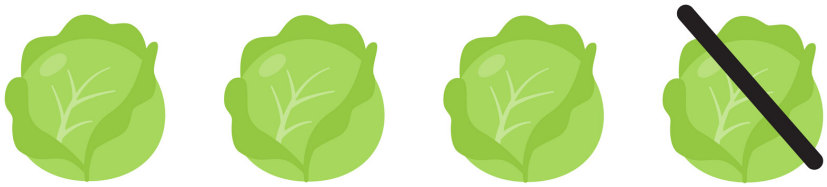

4 - 1 = ?

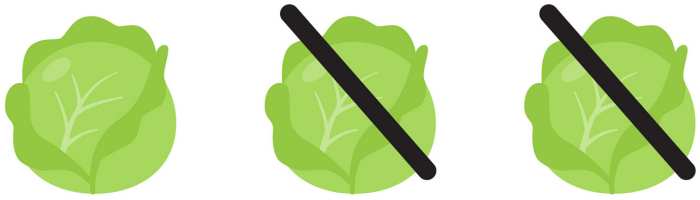

3 - 2 = ?

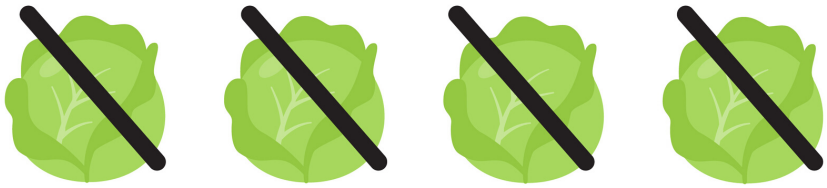

4 - 4 = ?

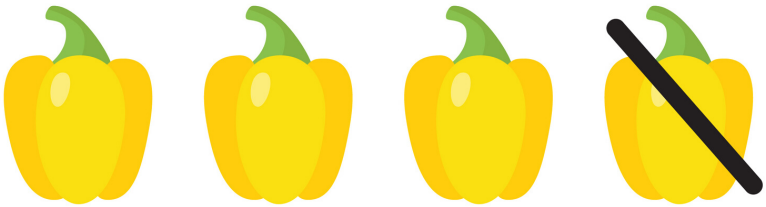

4 - 1 = 3

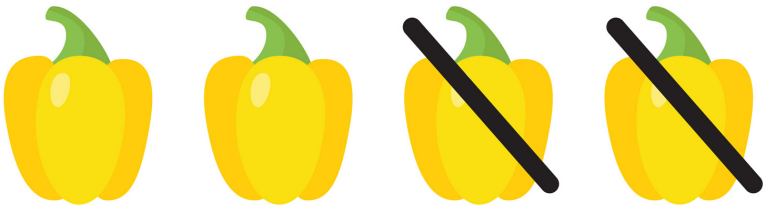

4 - 2 = ?

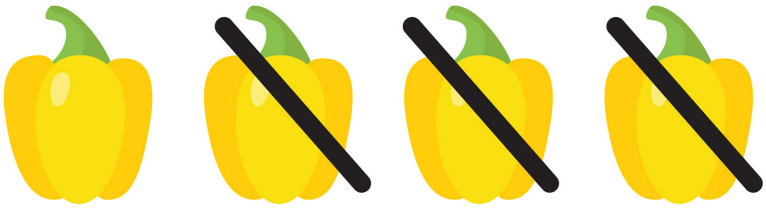

4 - 3 = ?

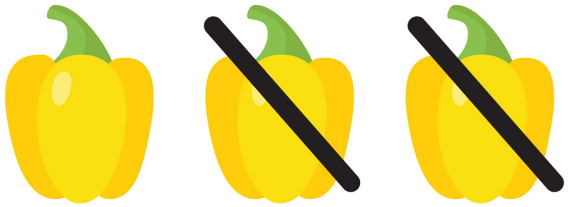

3 - 2 = ?

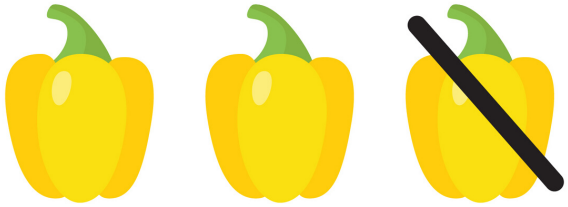

3 - 1 = ?

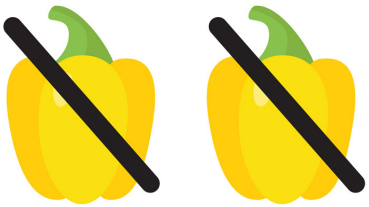

2 - 2 = ?

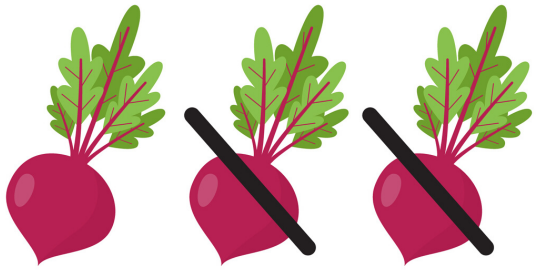

3 - 2 = 2

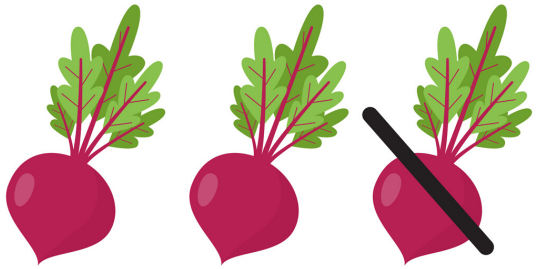

3 - 1 = ?

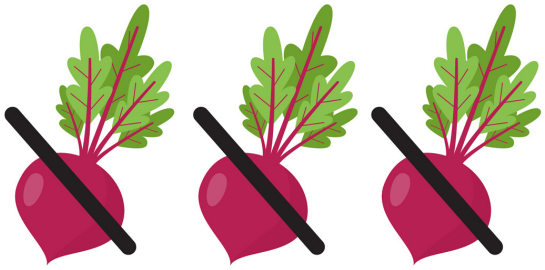

3 - 3 = ?

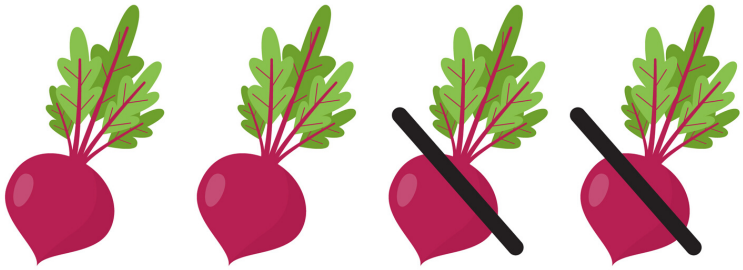

4 - 2 = ?

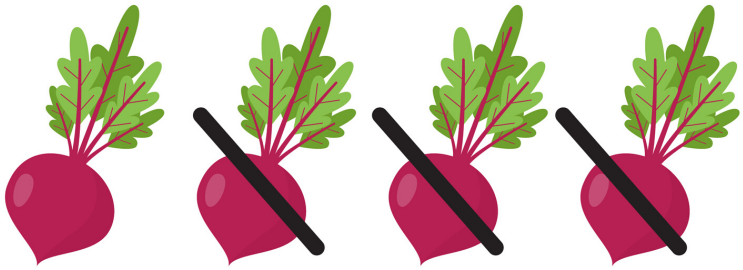

4 - 3 = ?

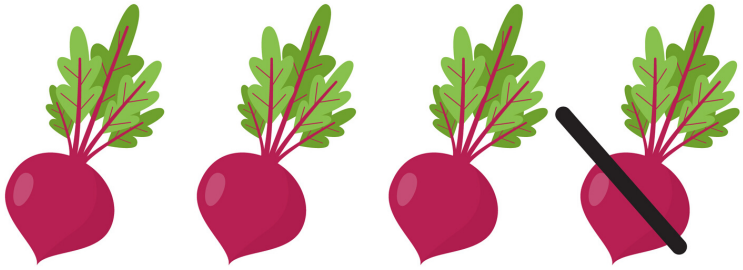

4 - 1 = ?

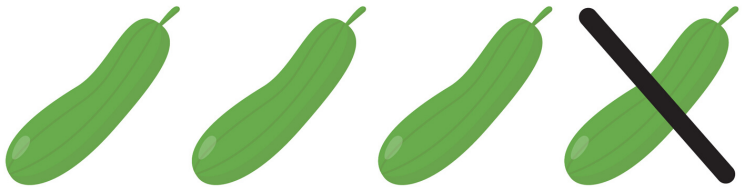

4 - 1 = 3

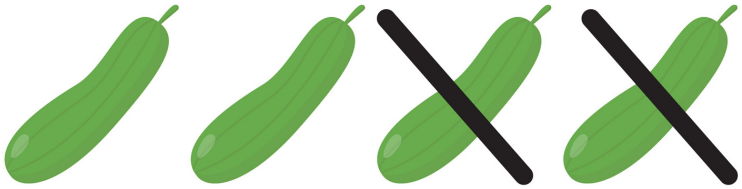

4 - 2 = ?

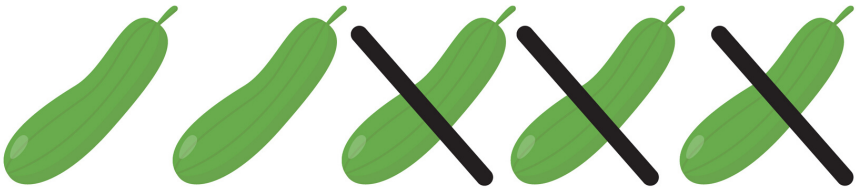

5 - 3 = ?

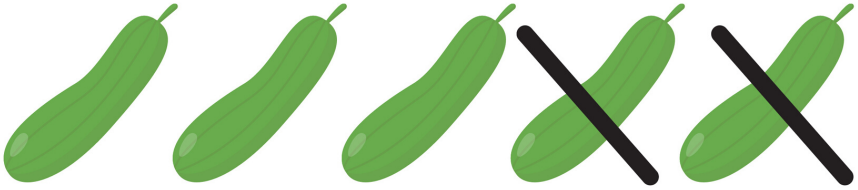

5 - 2 = ?

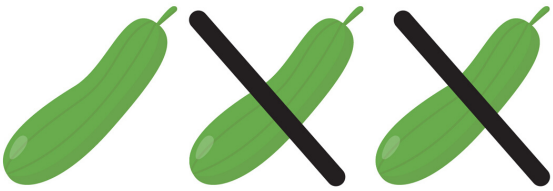

3 - 2 = ?

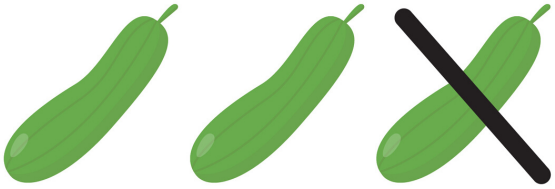

3 - 1 = ?

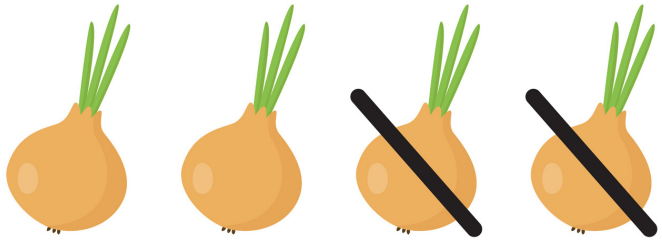

4 - 2 = 2

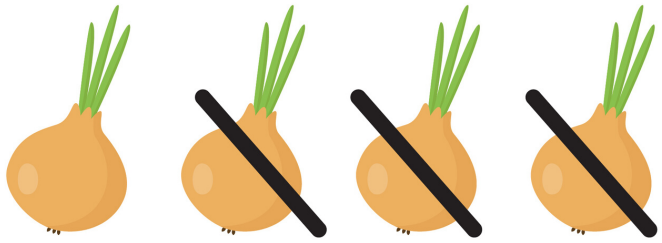

4 - 3 = ?

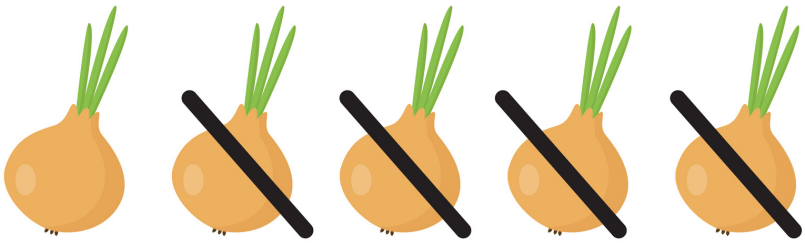

5 - 4 = ?

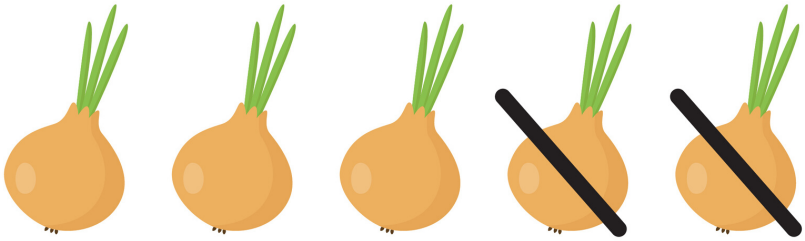

5 - 2 = ?

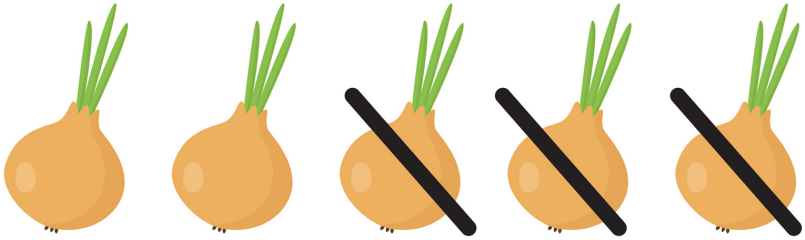

5 - 3 = ?

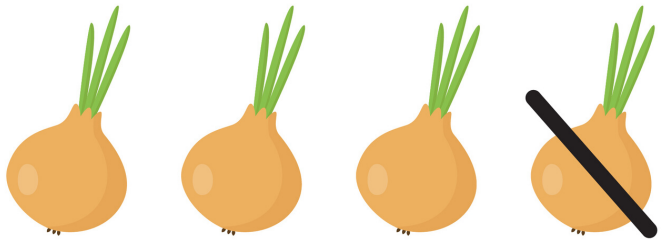

4 - 1 = ?

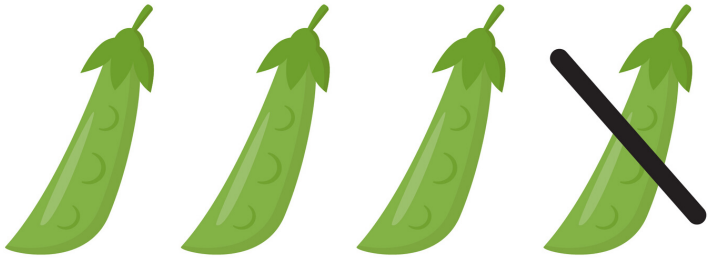

4 - 1 = 3

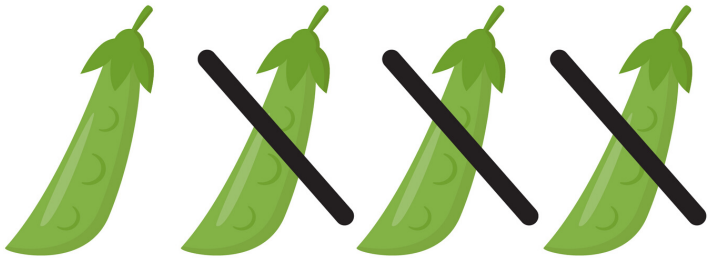

4 - 3 = ?

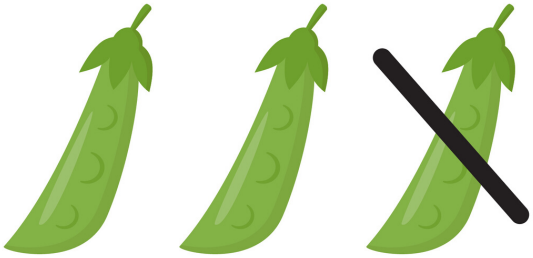

3 - 1 = ?

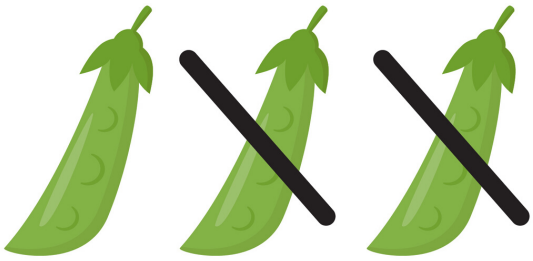

3 - 2 = ?

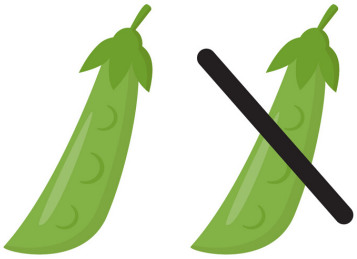

2 - 1 = ?

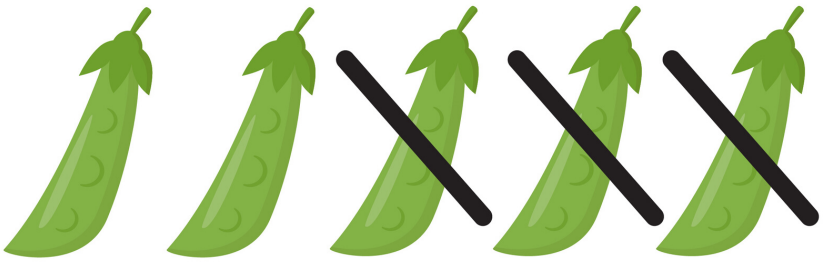

5 - 3 = ?

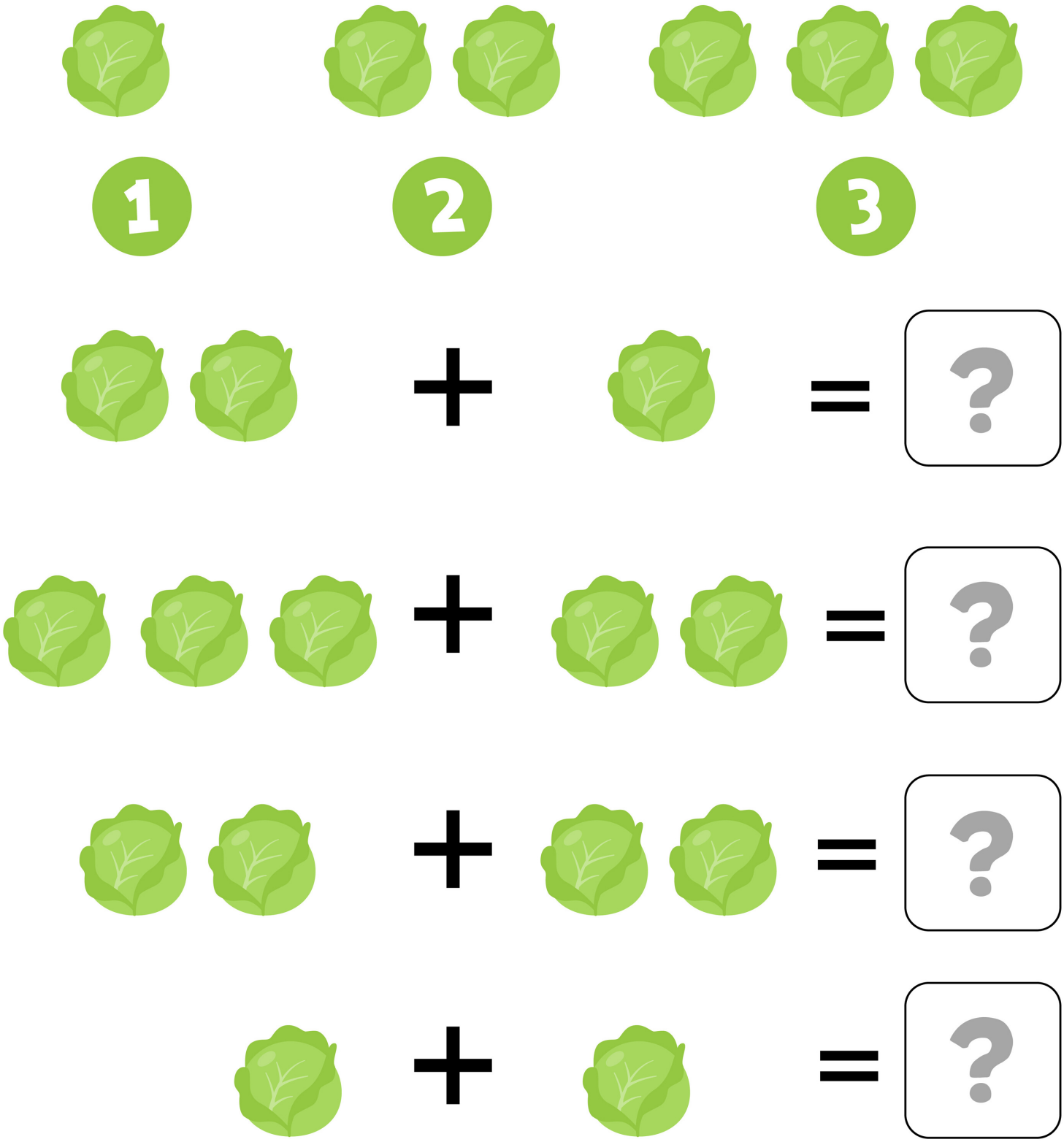
1
2
3
+
=
?
+
=
?
+
=
?
+
=

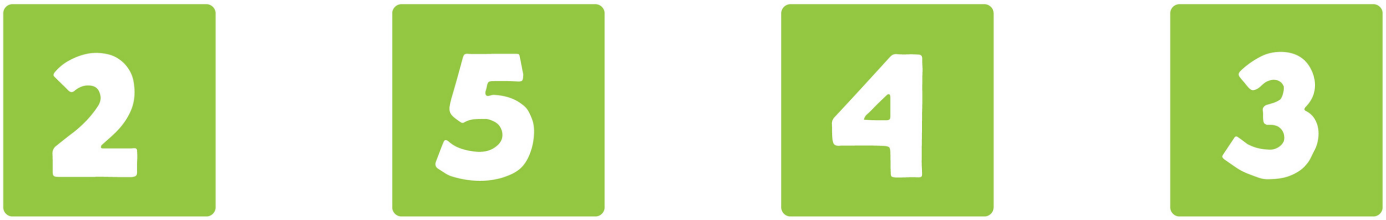

?

2
5
4
3

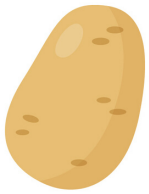 = 1

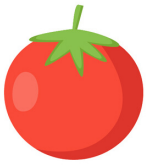 = 2

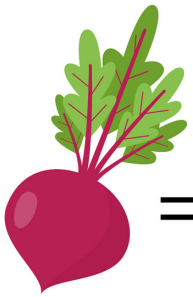 = 3

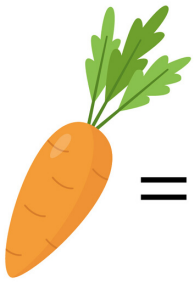 = 4

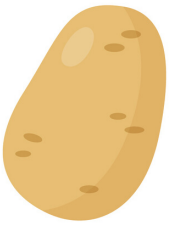 + 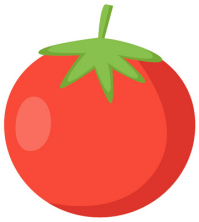 =

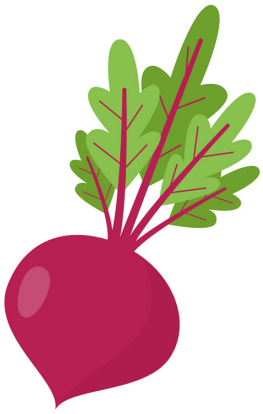 + 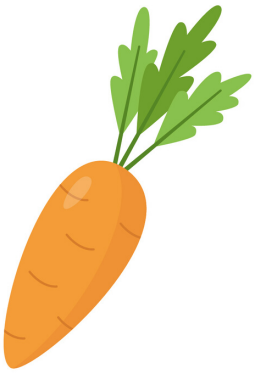 =

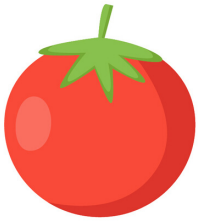 + 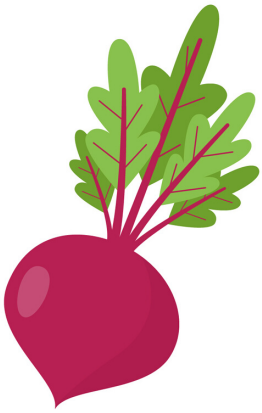 =

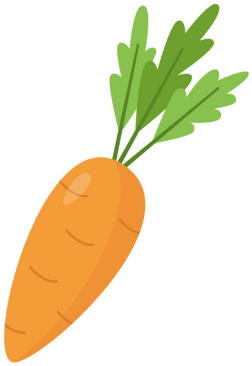 + 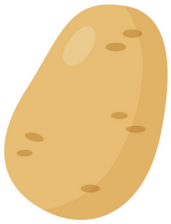 =

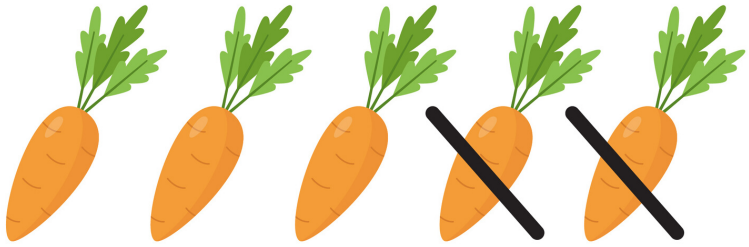

5 - 2 = 3

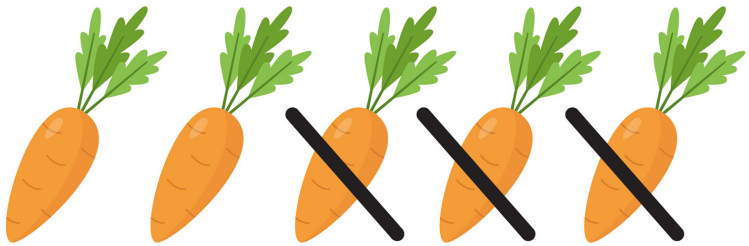

5 - 3 = ?

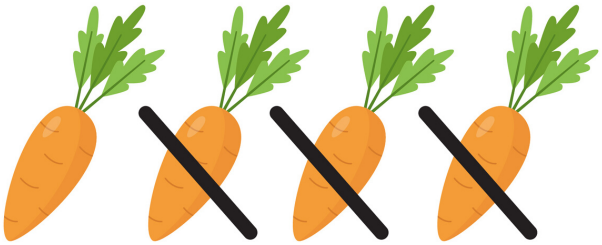

4 - 3 = ?

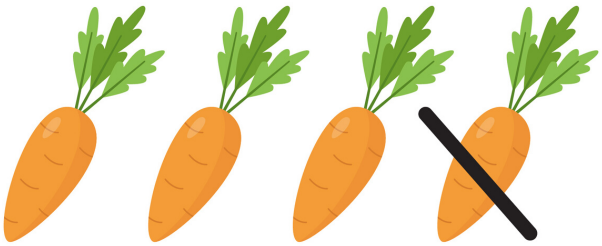

4 - 1 = ?

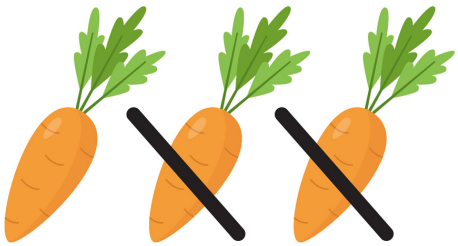

3 - 2 = ?

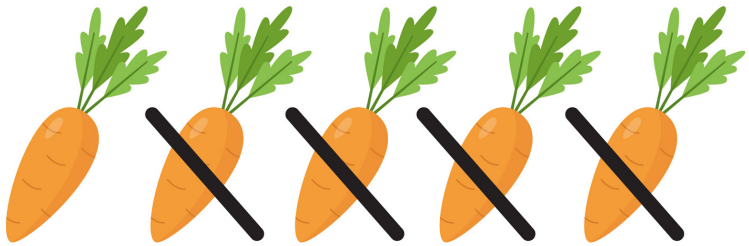

5 - 4 = ?